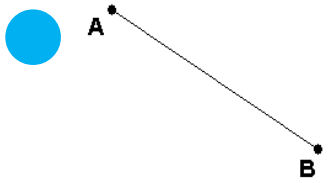

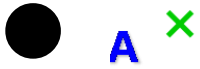

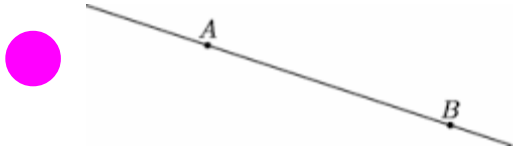

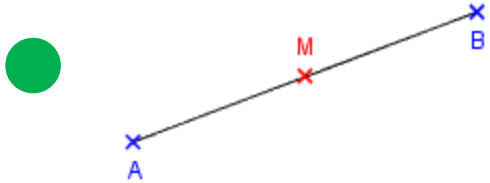

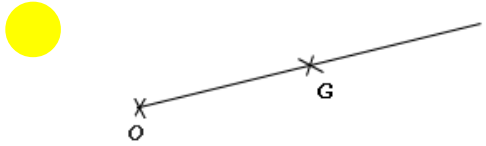

Associe chaque dessin à son nom.

1

Maitriser le lexique de géométrie.

demi-droite

milieu

droite

point

segment

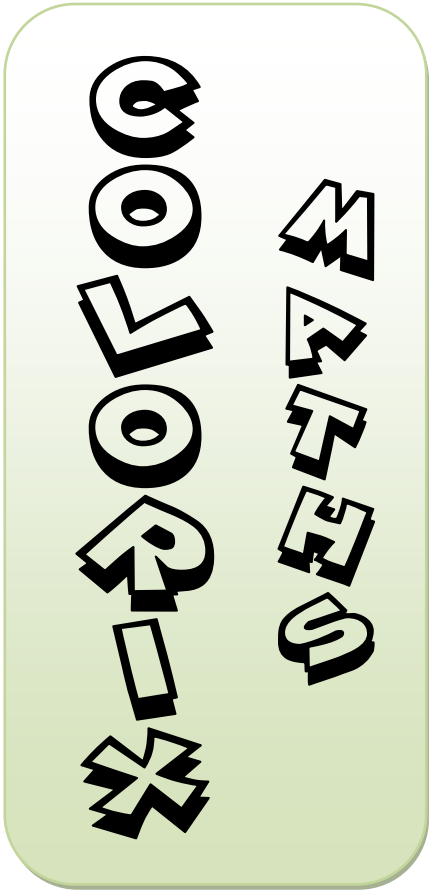

http://www.jeuxdecole.net.

Mesurer des segments.

MATHS

COLORIS

Associe chaque segment à sa mesure.

	2
_____	3,5 cm
_____	4,2 cm
_____	5 cm
_____	4,6 cm
_____	3,8 cm

http://www.jeuxdecole.net.

A l'aide de ton compas, trouve combien d'unité u contient chaque segment. u

3	
3 fois	
2 fois	
4 fois	
5 fois	

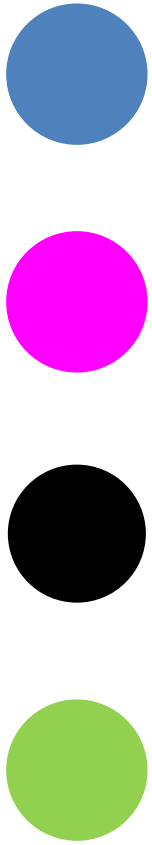

Reporter des mesures.

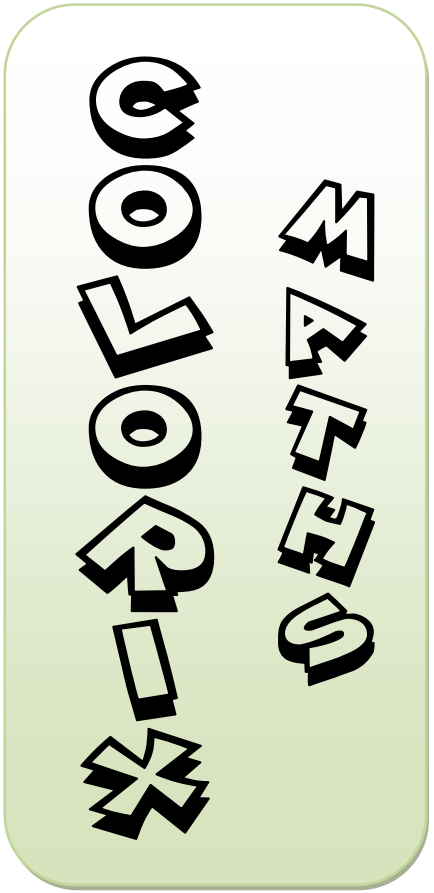

Indique si les points sont alignés

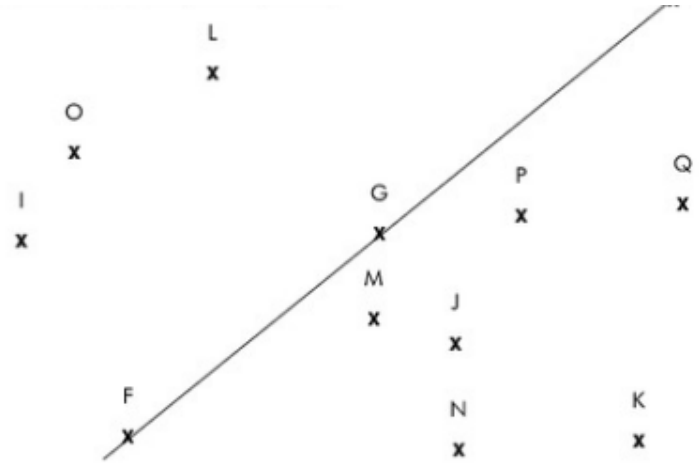

- I, O, L
- O, J, K
- M, J, K
- F, M, Q

4
alignés
non alignés

Repérer des alignements.

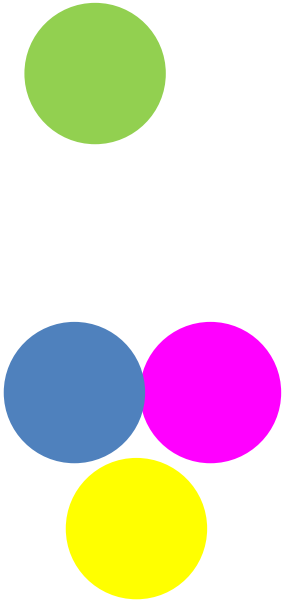

MATHS COLORIE

http://www.jeuxdecole.net.

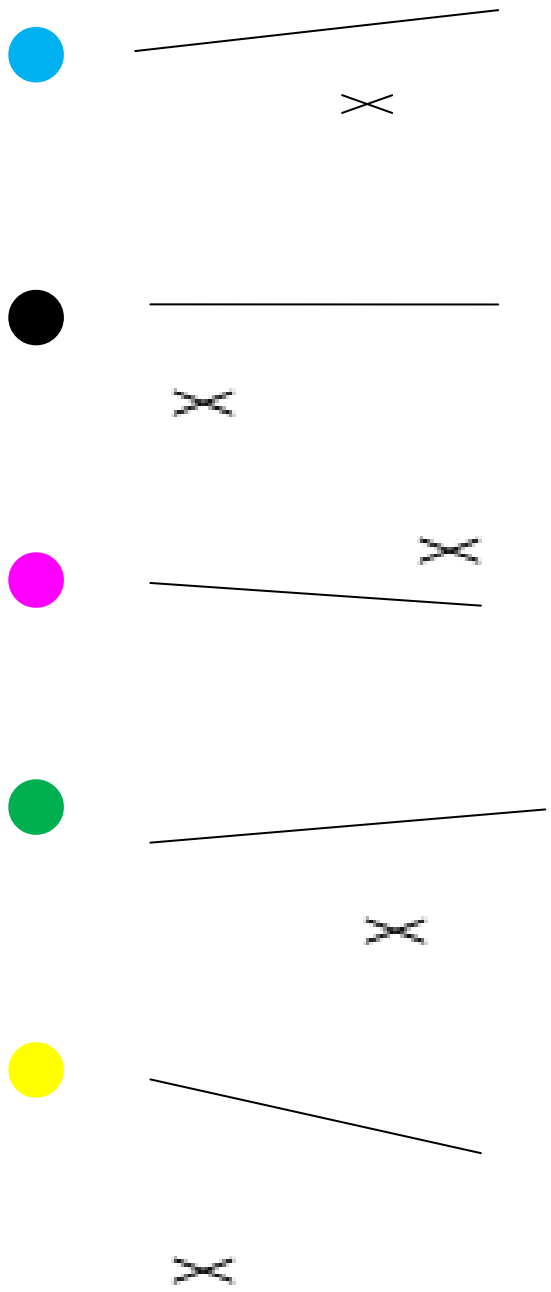

Mesure la plus courte distance entre le point et la droite.

5
1,3 cm
1 cm
7 mm
2,3 cm
1,4 cm

Mesurer la distance entre un point et une droite.

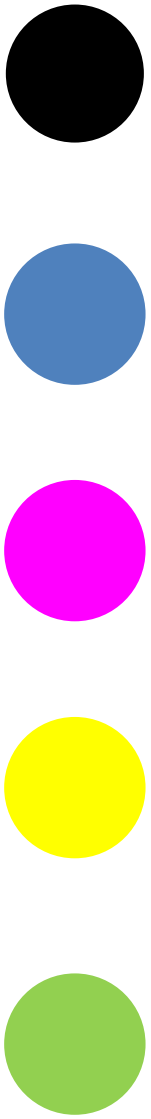

MATHS COLORIX

http://www.jeuxdecole.net.