www.jeuxdecolorier.fr

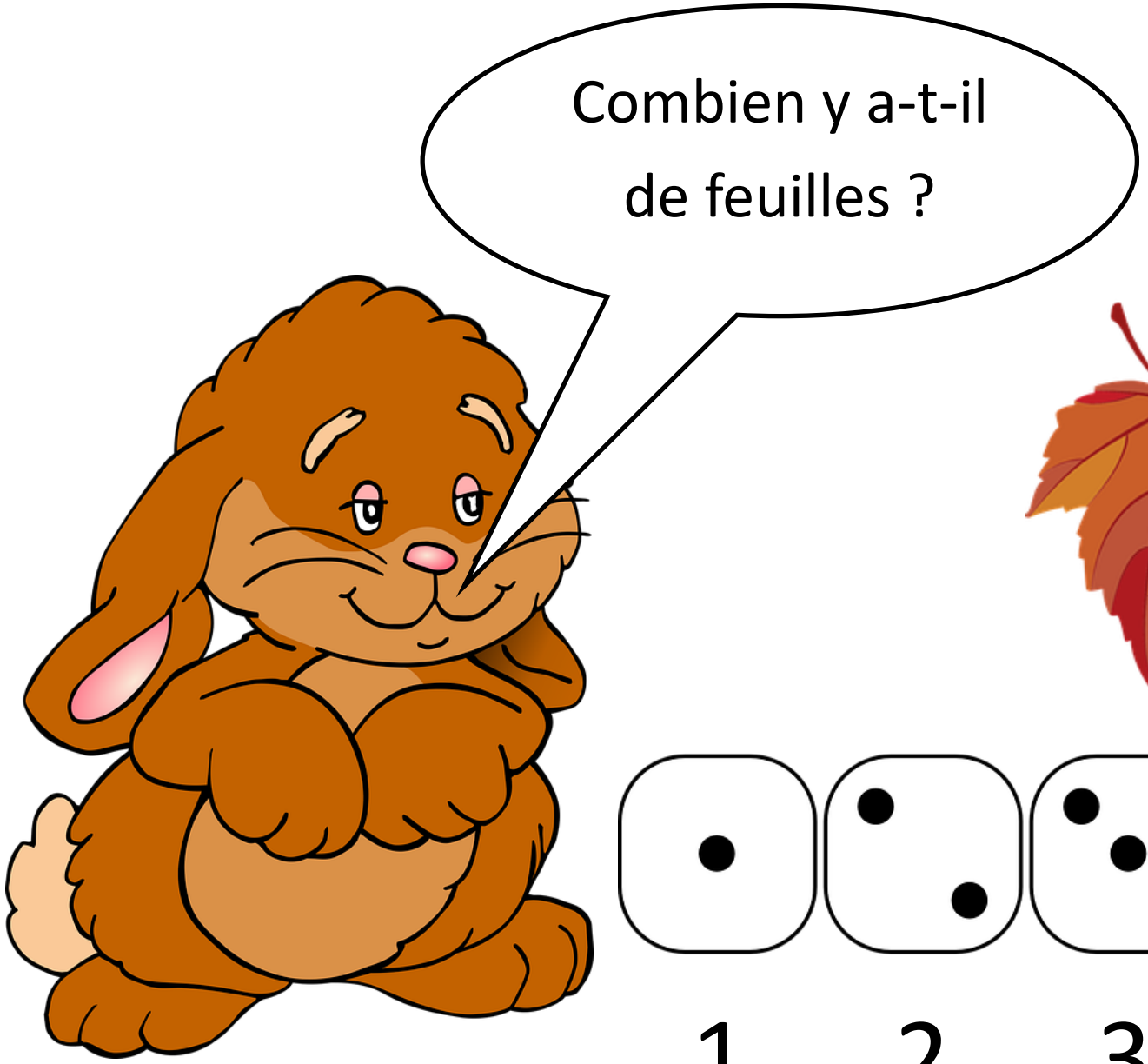

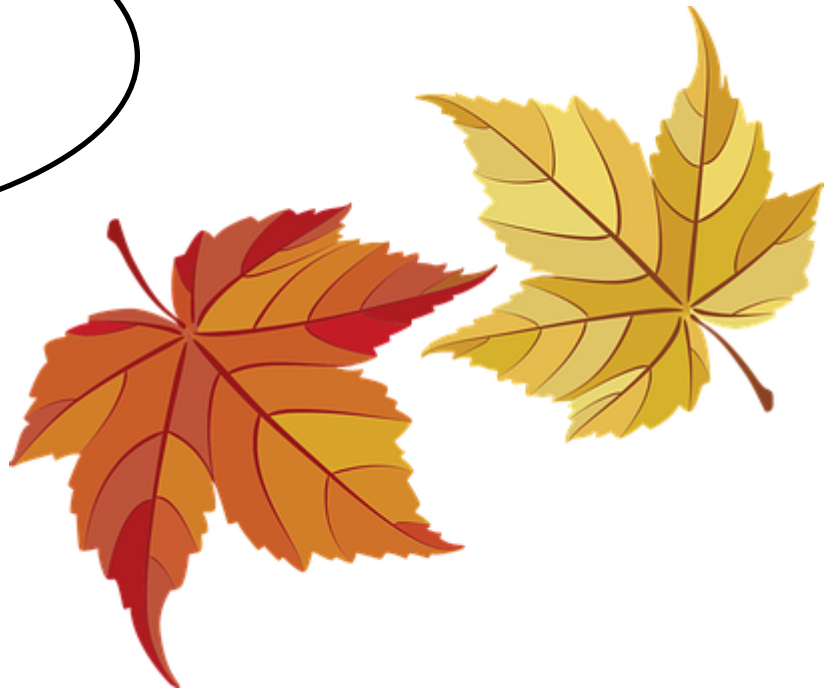

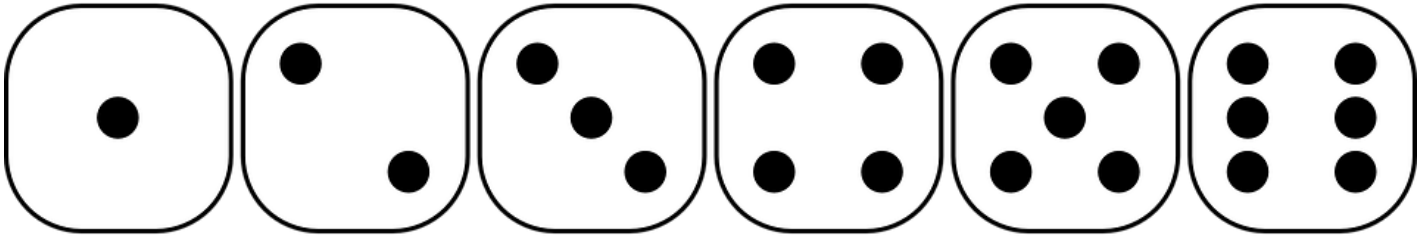

1 2 3 4 5 6

www.jeuxdecolenet

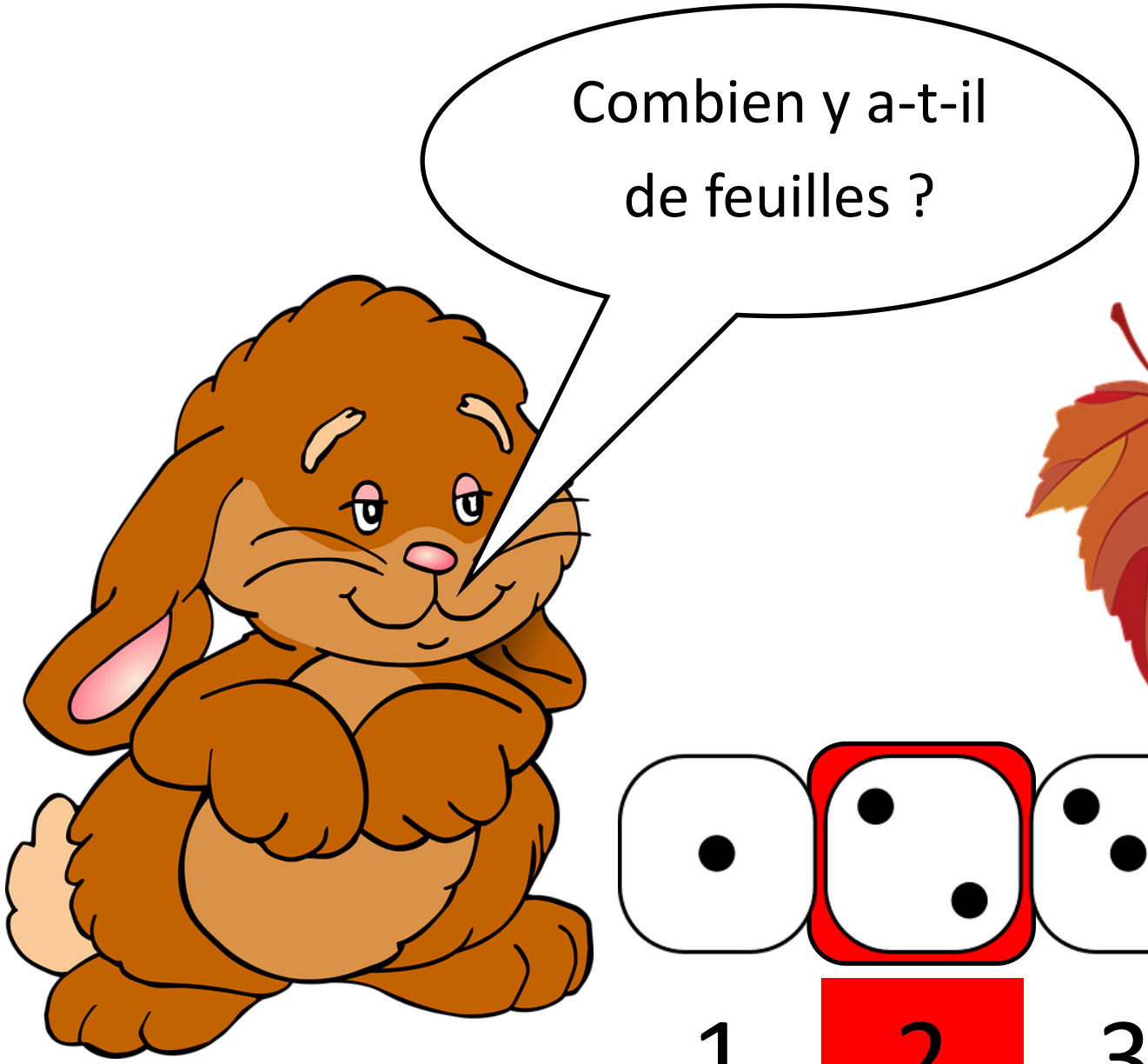

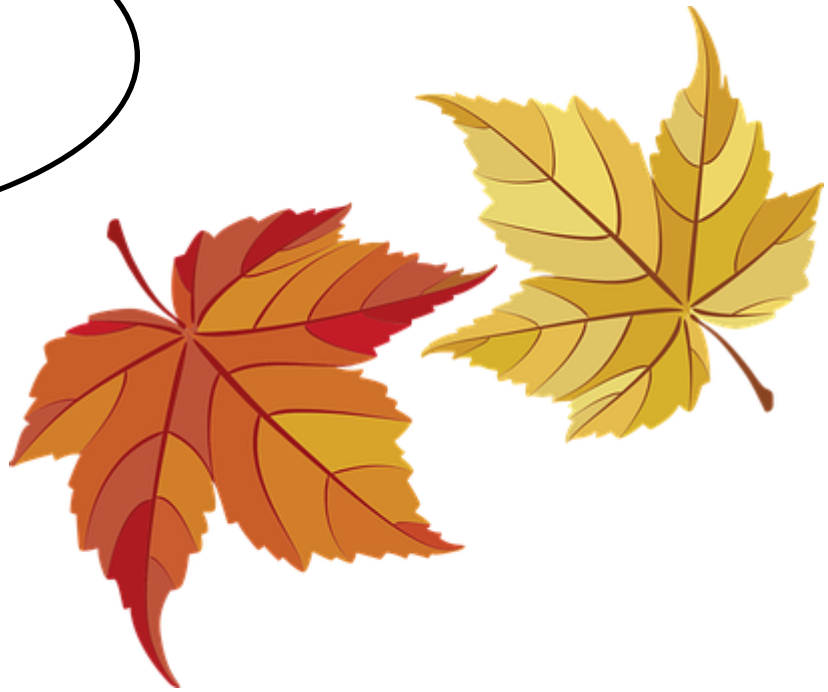

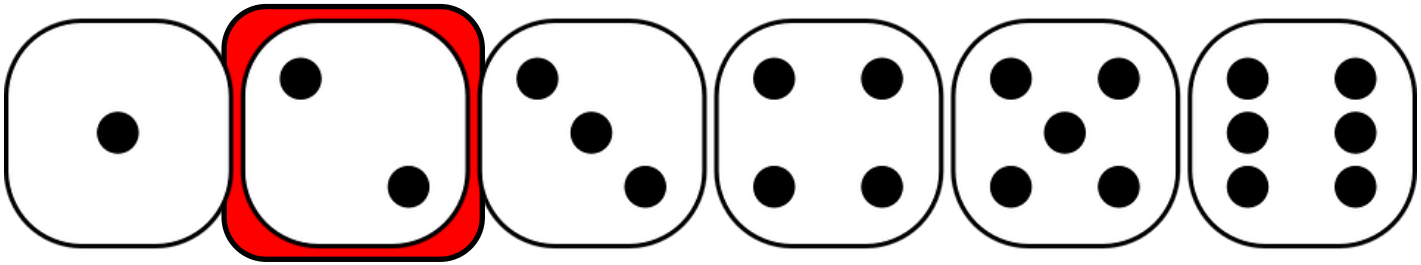

1 2 3 4 5 6

www.jeuxdecolene.fr

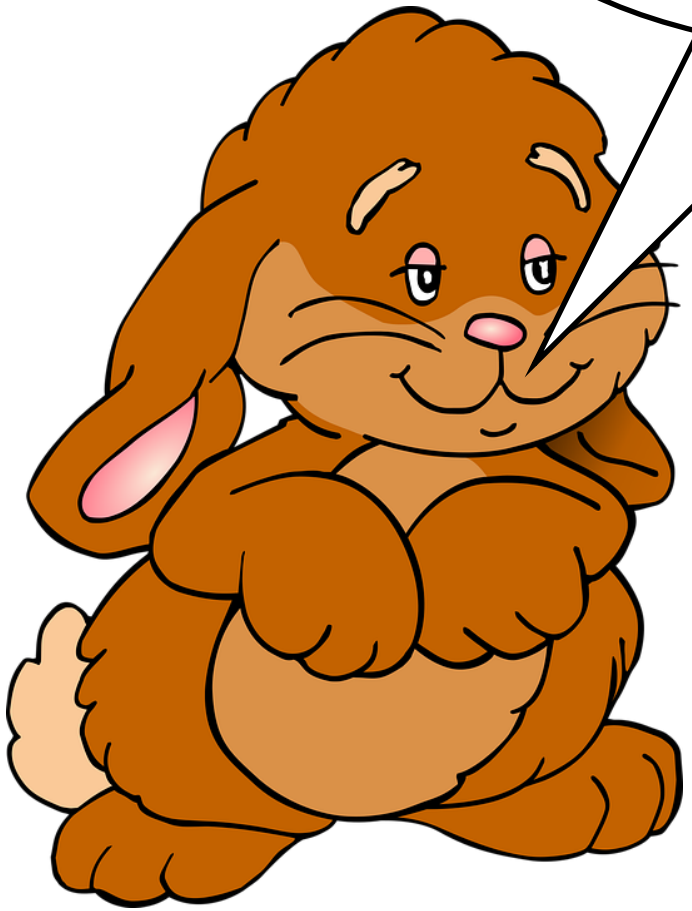

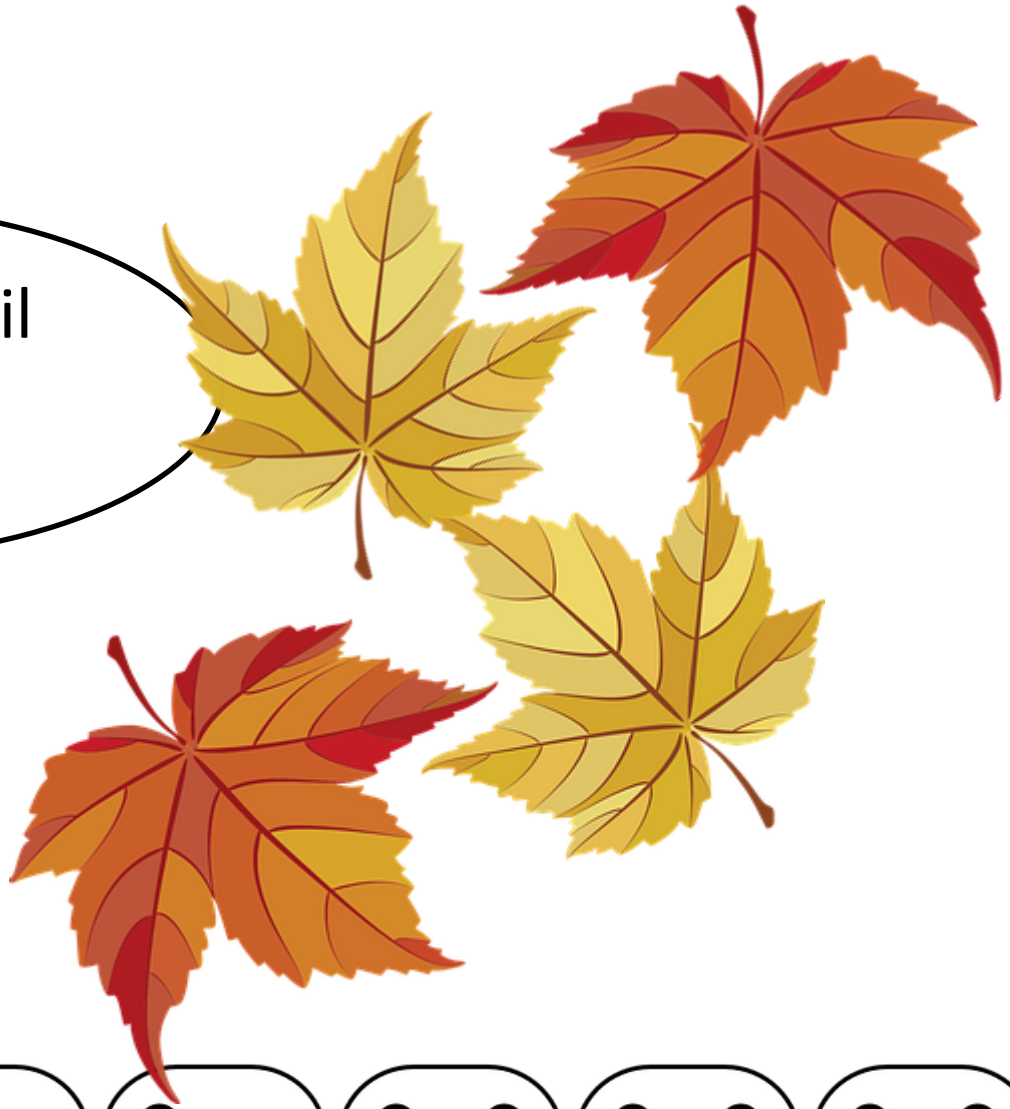

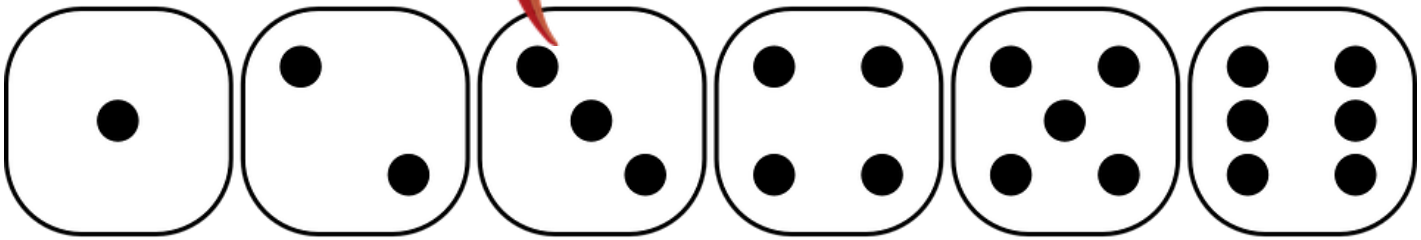

Combien y a-t-il de feuilles ?

1 2 3 4 5 6

www.jeuxdecolorier.fr

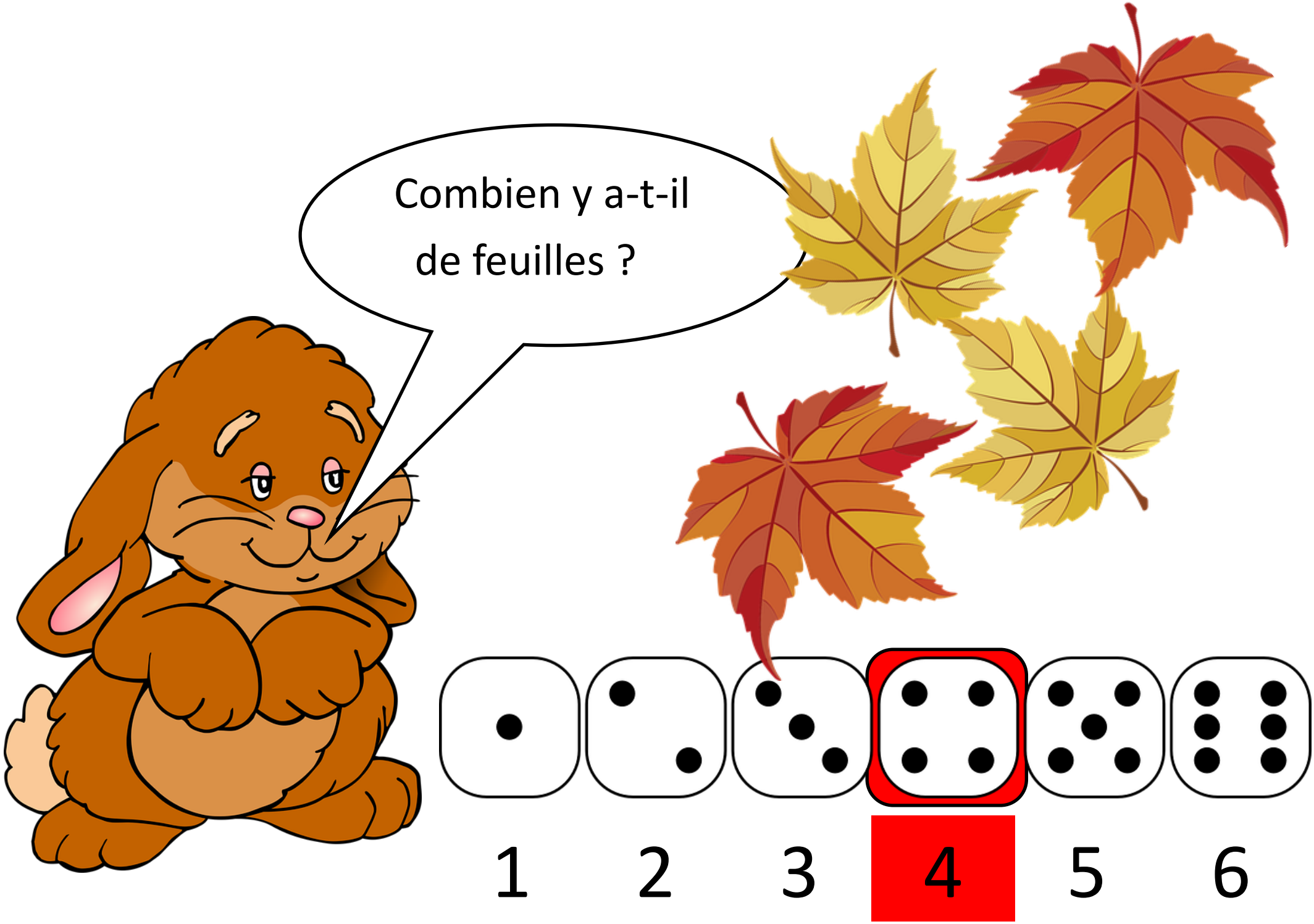

www.jeuxdecolle.net

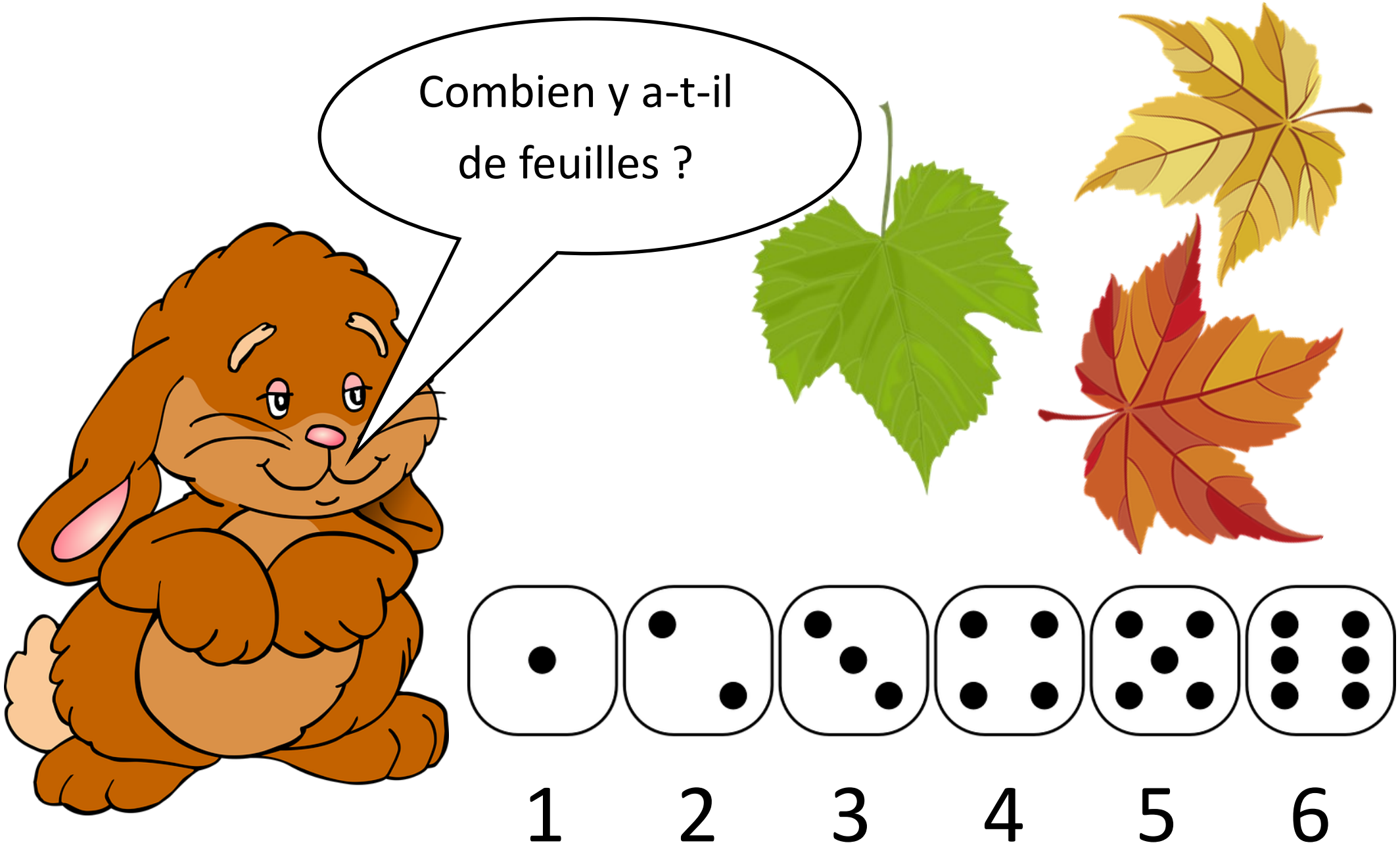

www.jeuxdecolene.fr

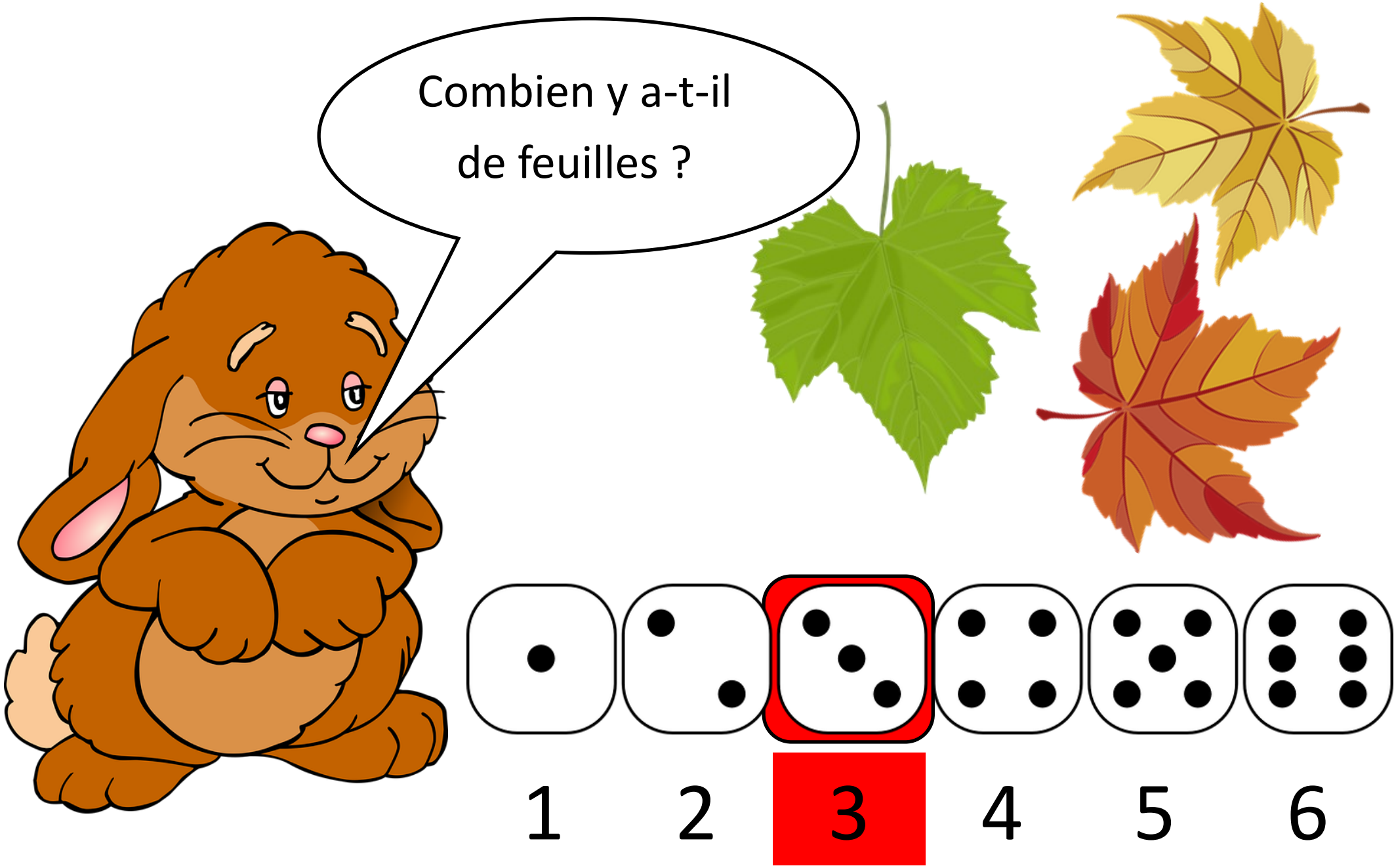

www.jeuxdecolene.fr

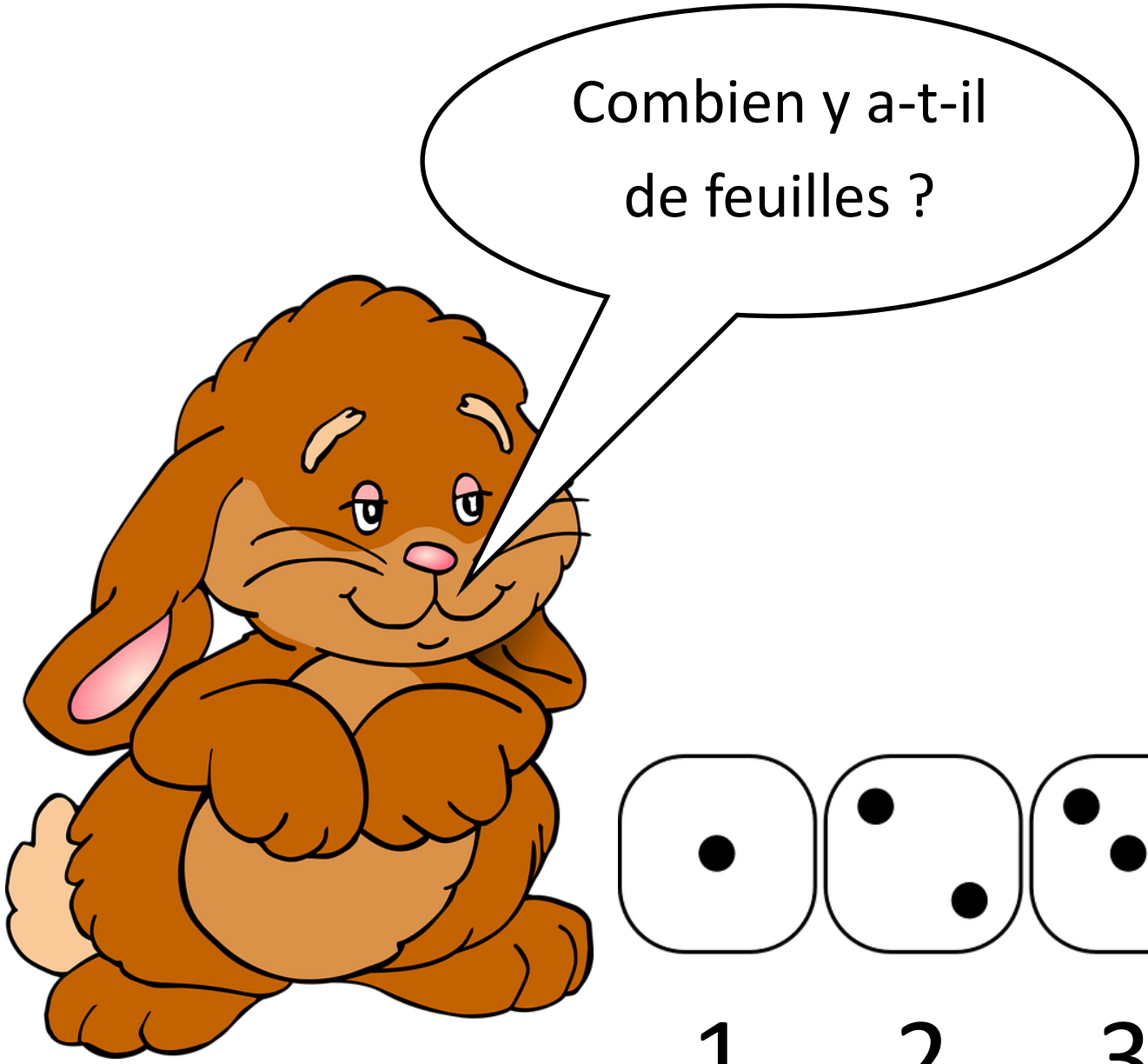

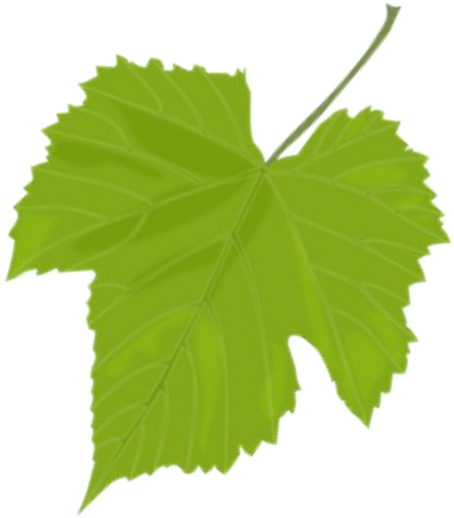

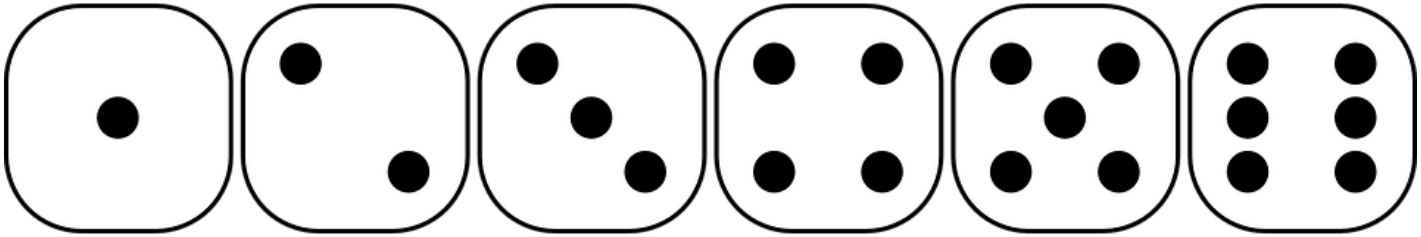

1 2 3 4 5 6

www.jeuxdecolene.fr

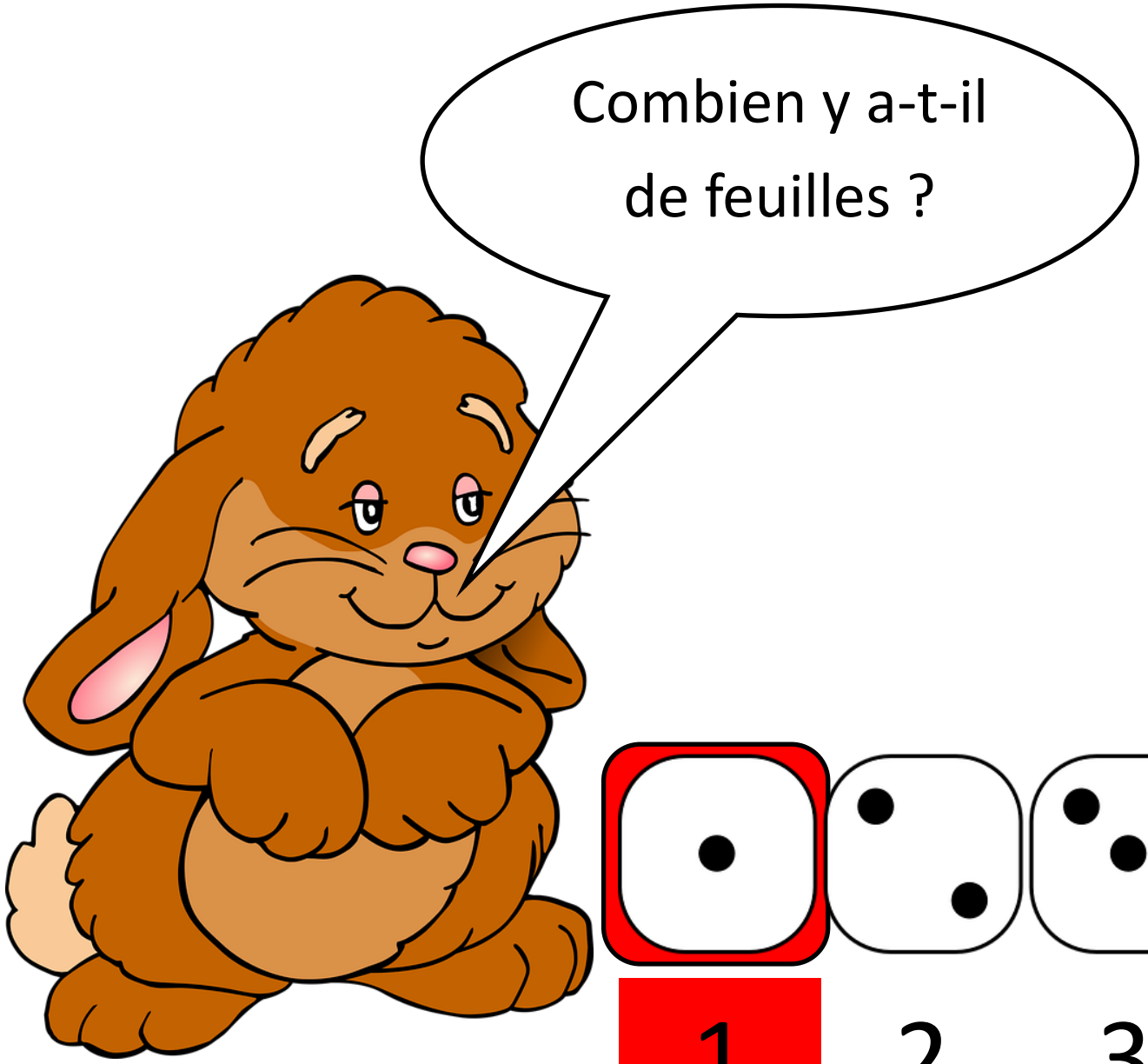

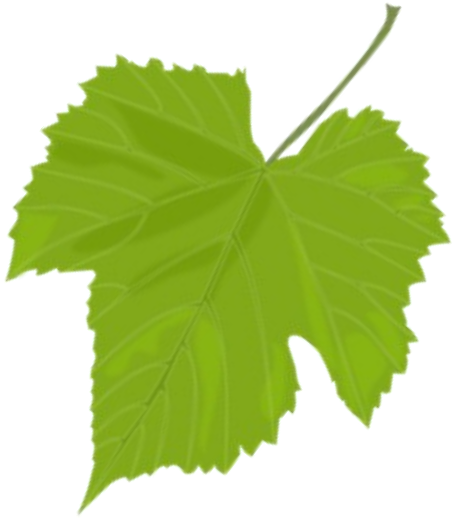

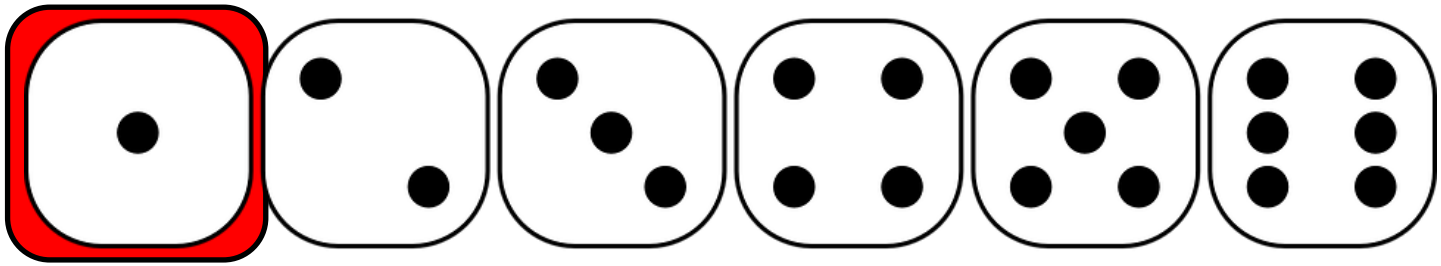

1 2 3 4 5 6

www.jeuxdecole.net

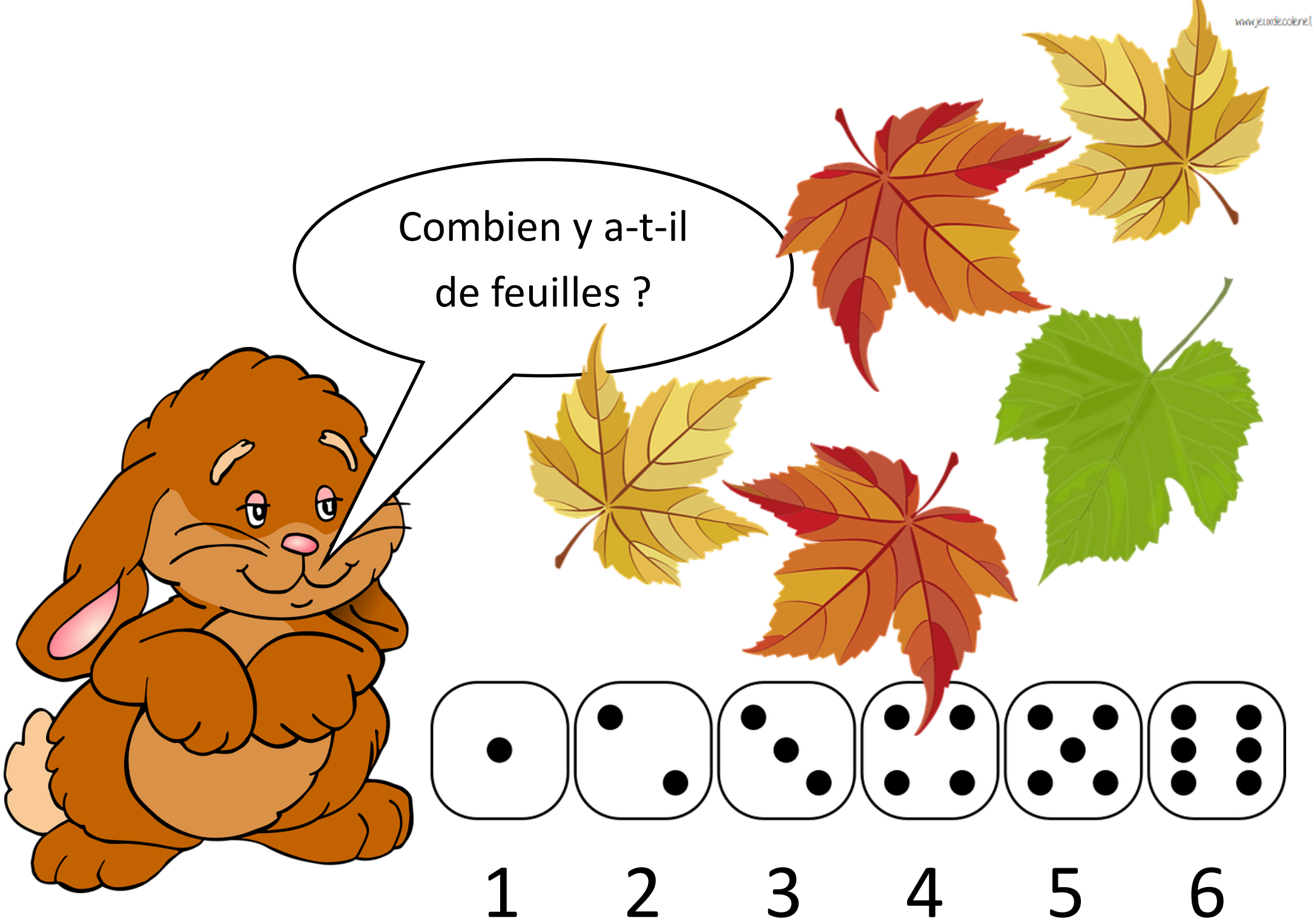

www.jeuxdecole.net

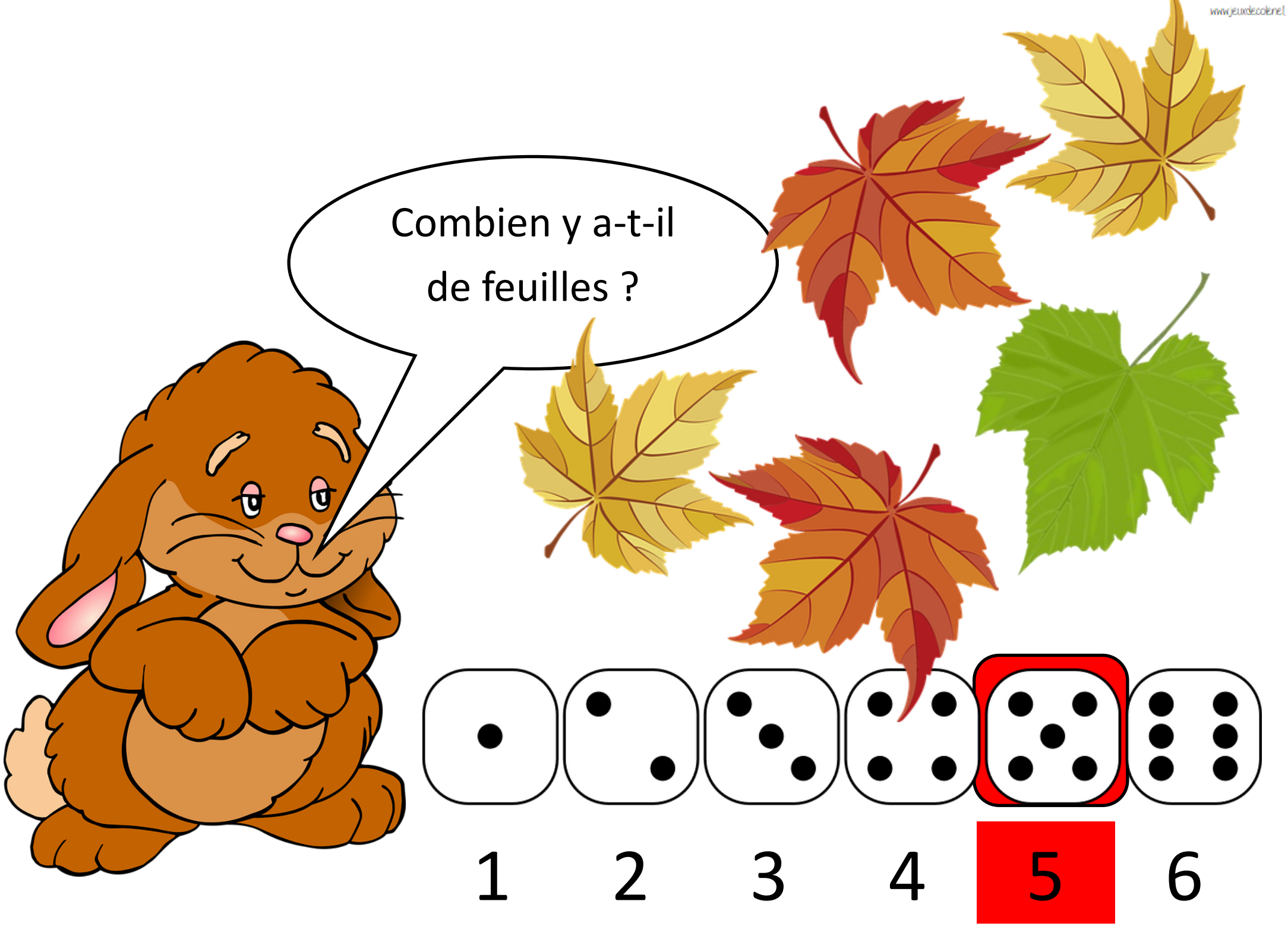