www.jeuxdecolenet

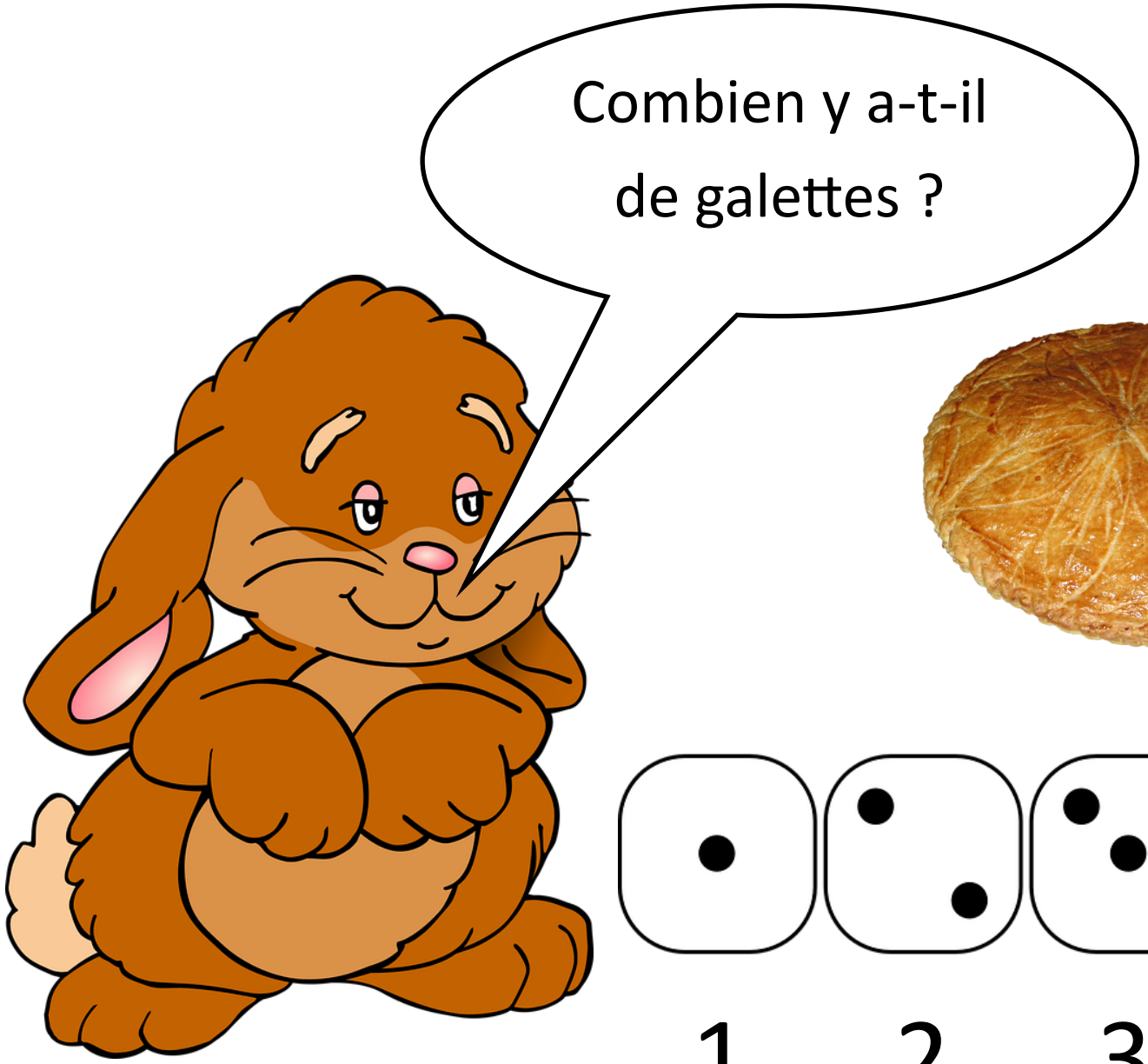

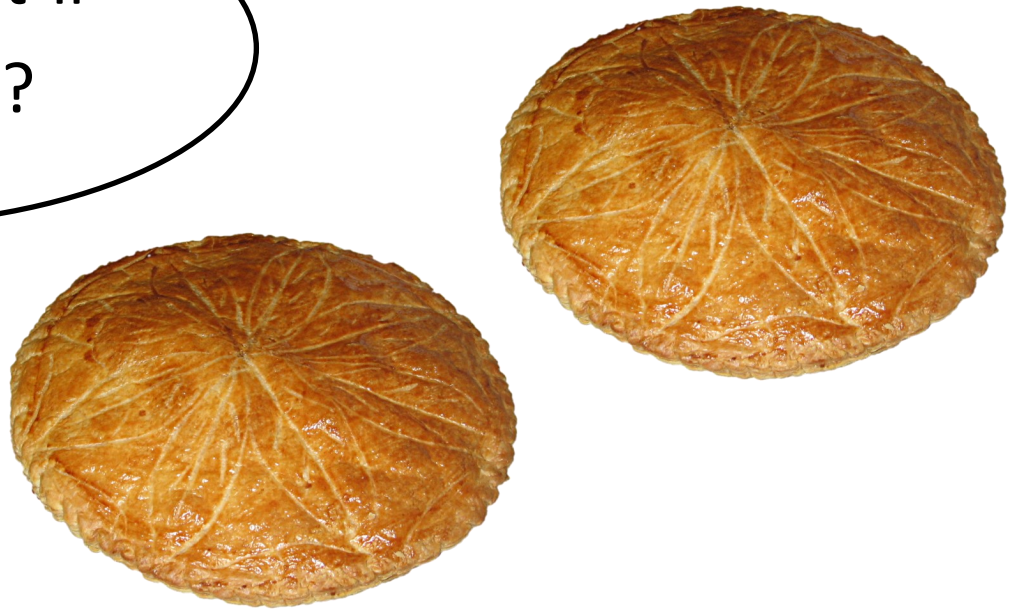

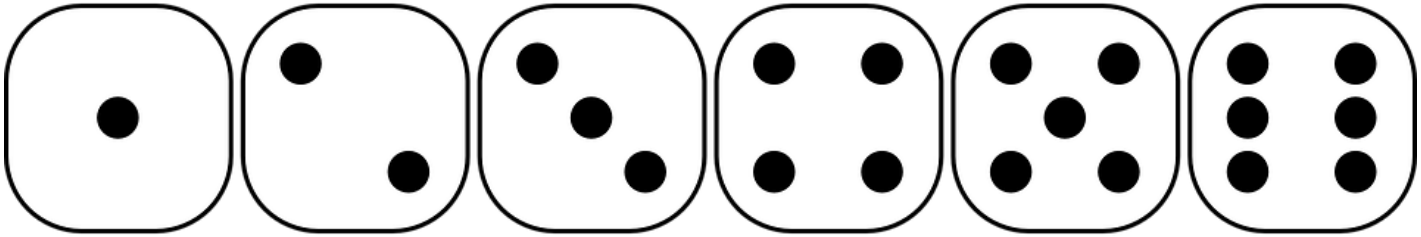

1 2 3 4 5 6

www.jeuxdecolenet

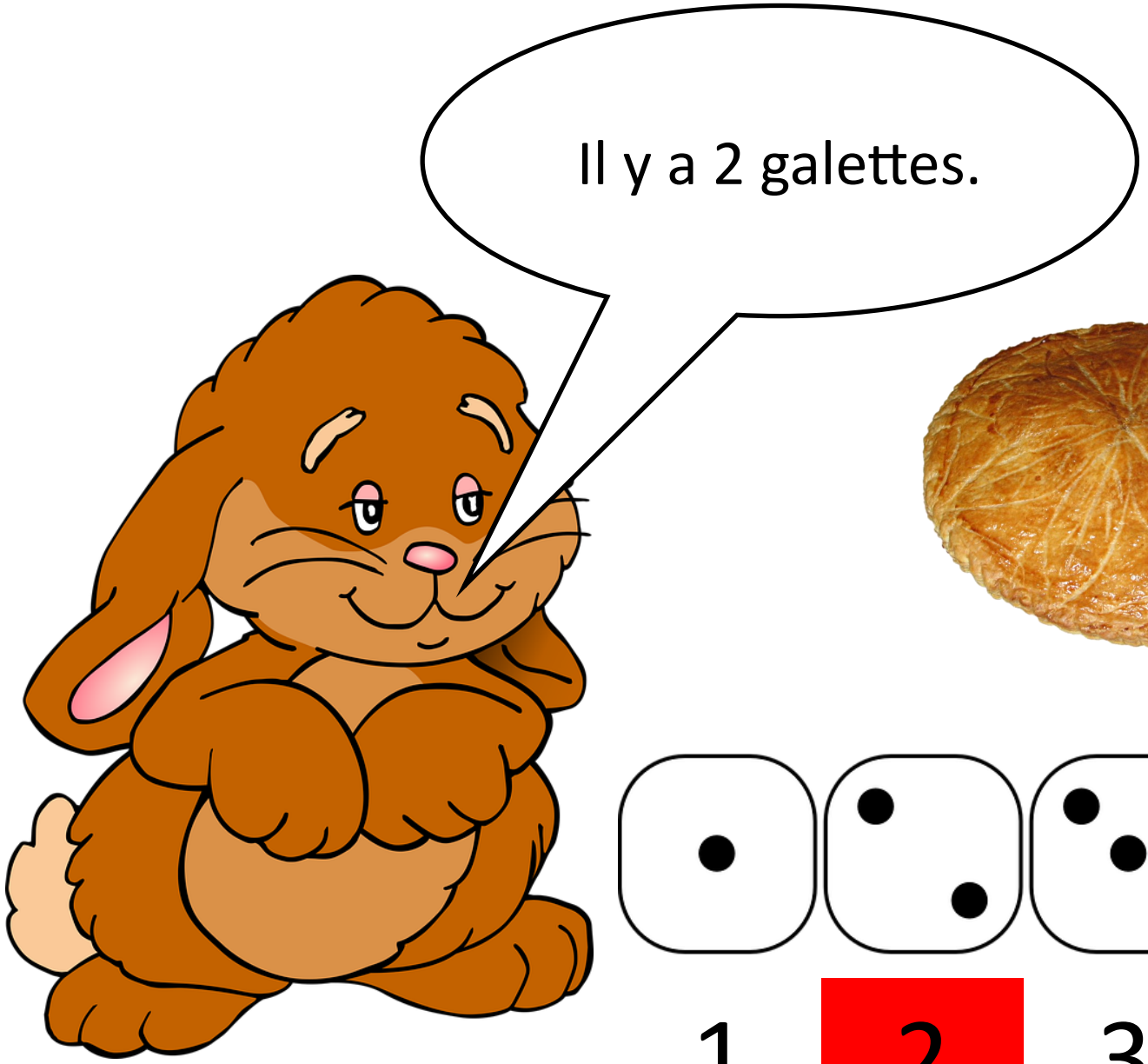

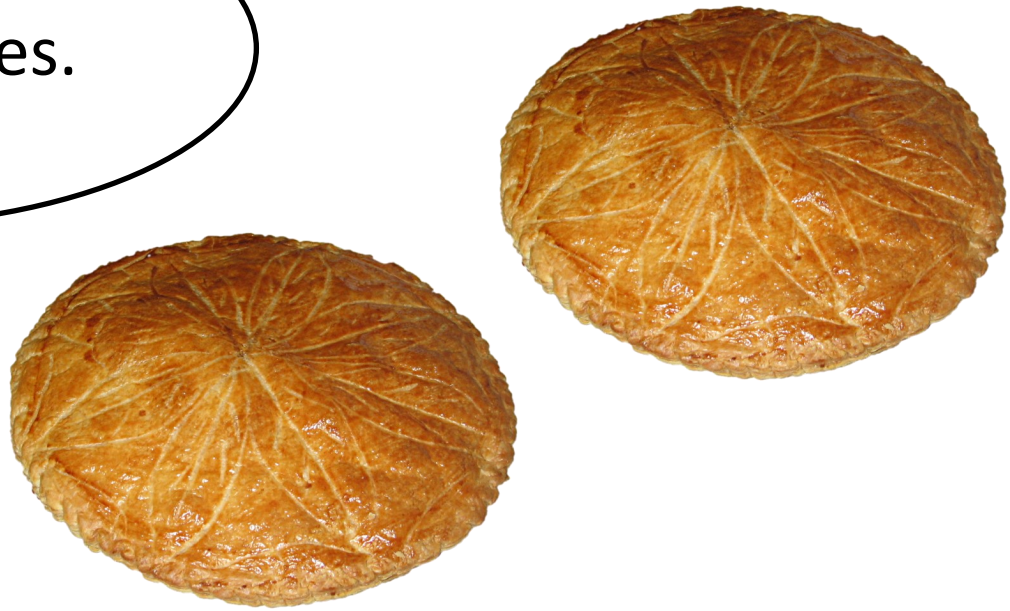

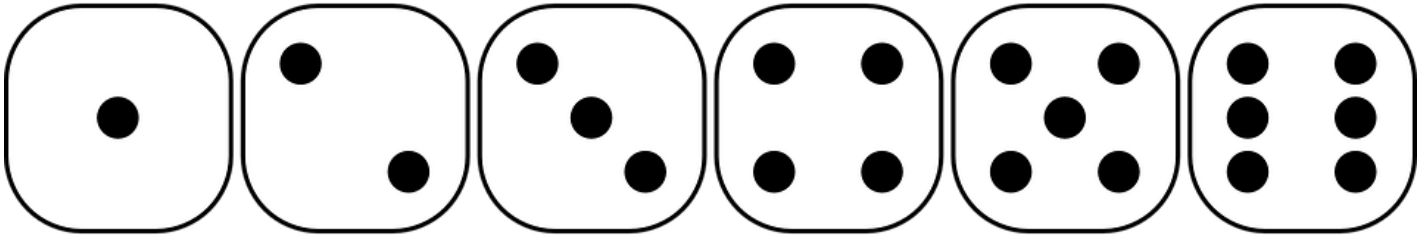

1 **2** 3 4 5 6

www.jeuxdecole.net

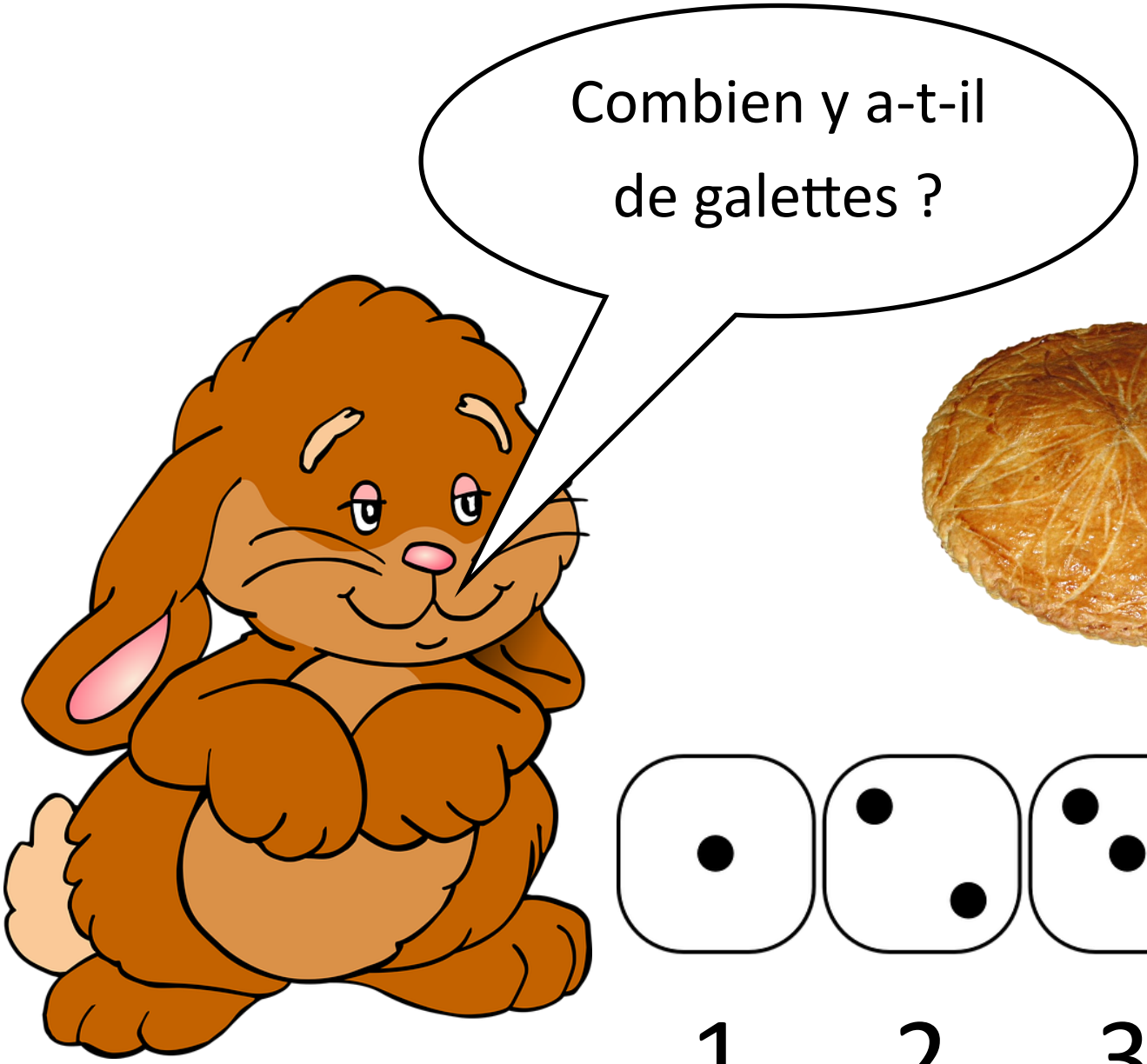

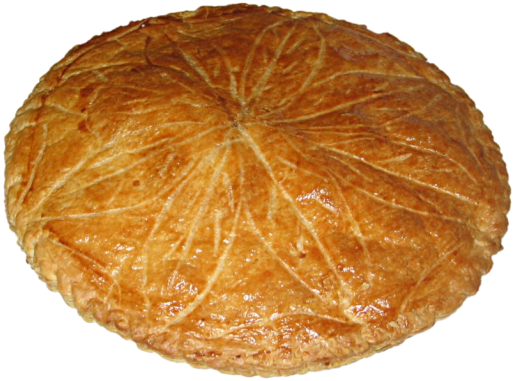

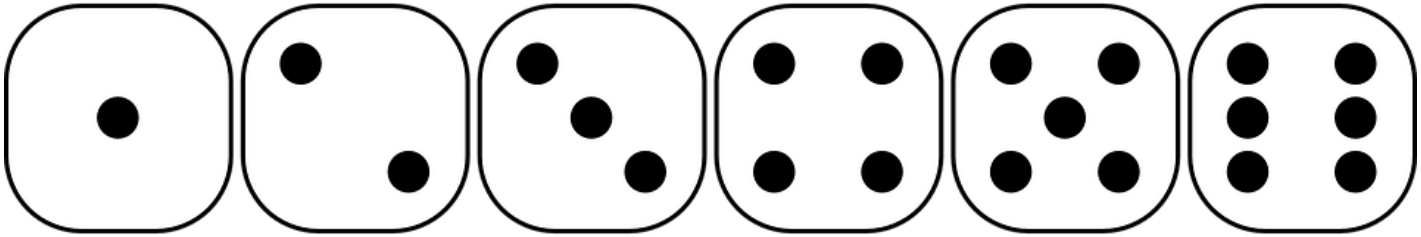

1 2 3 4 5 6

www.jeuxdecole.net

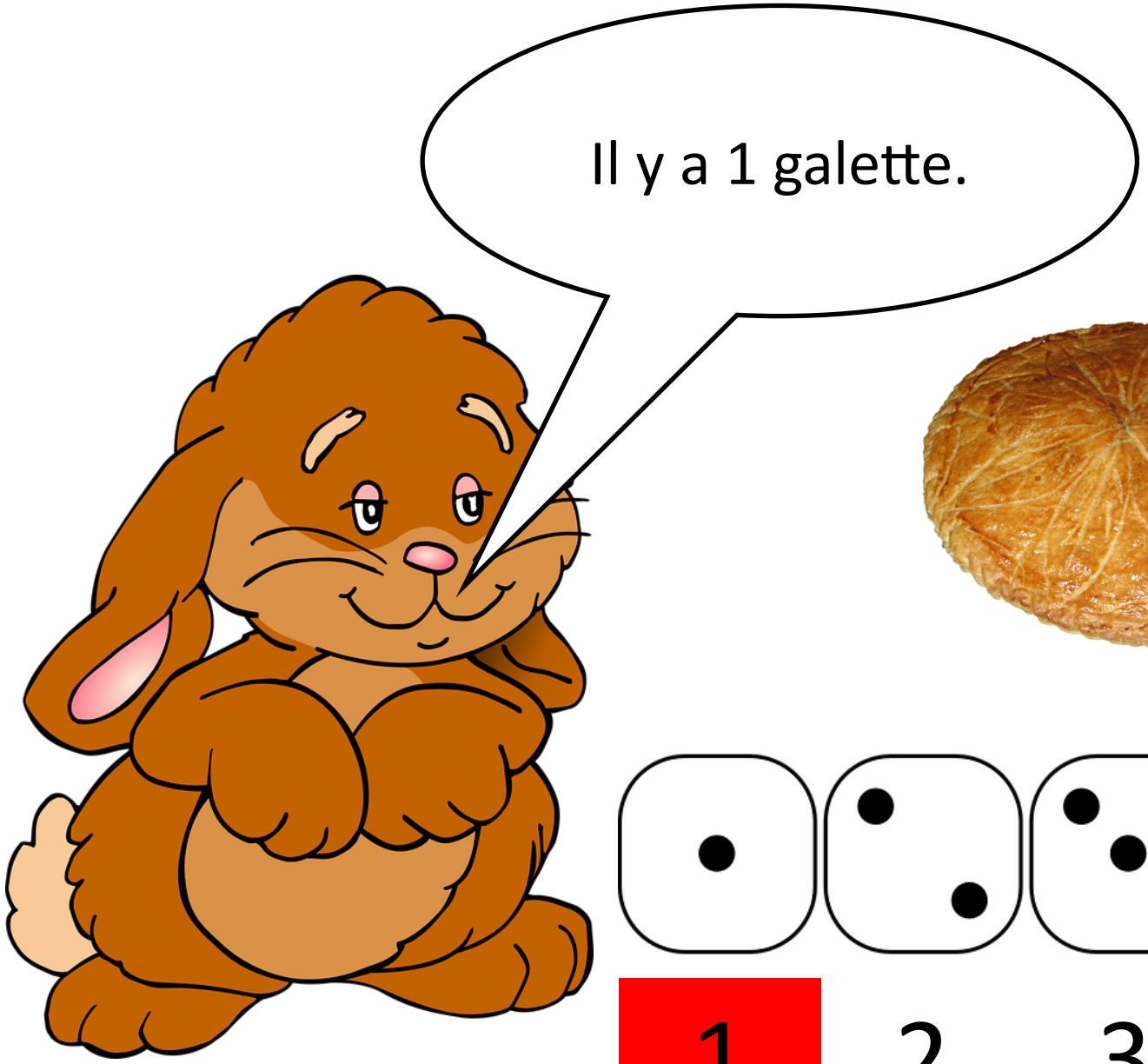

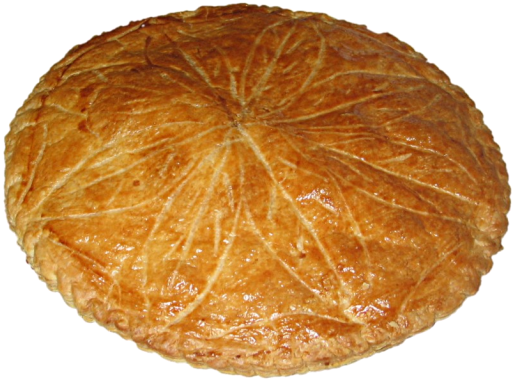

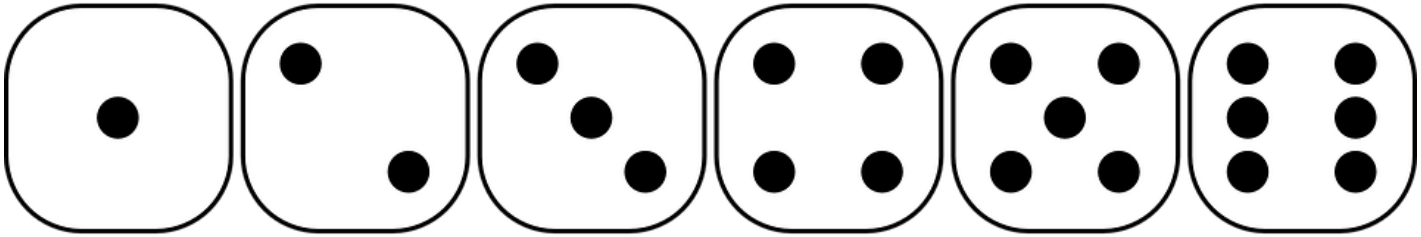

1 2 3 4 5 6

www.jeuxdecolenel

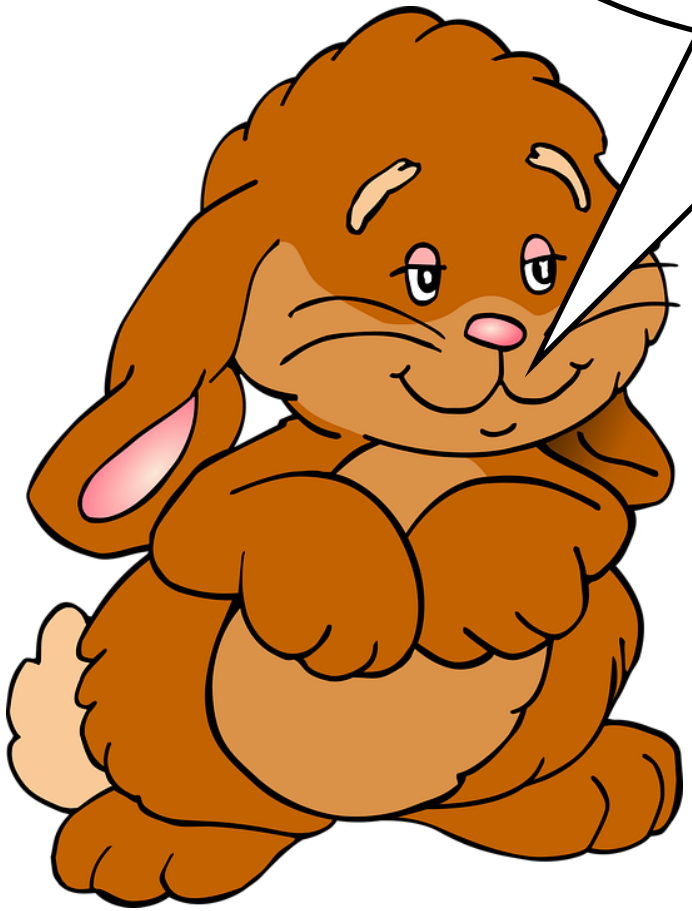

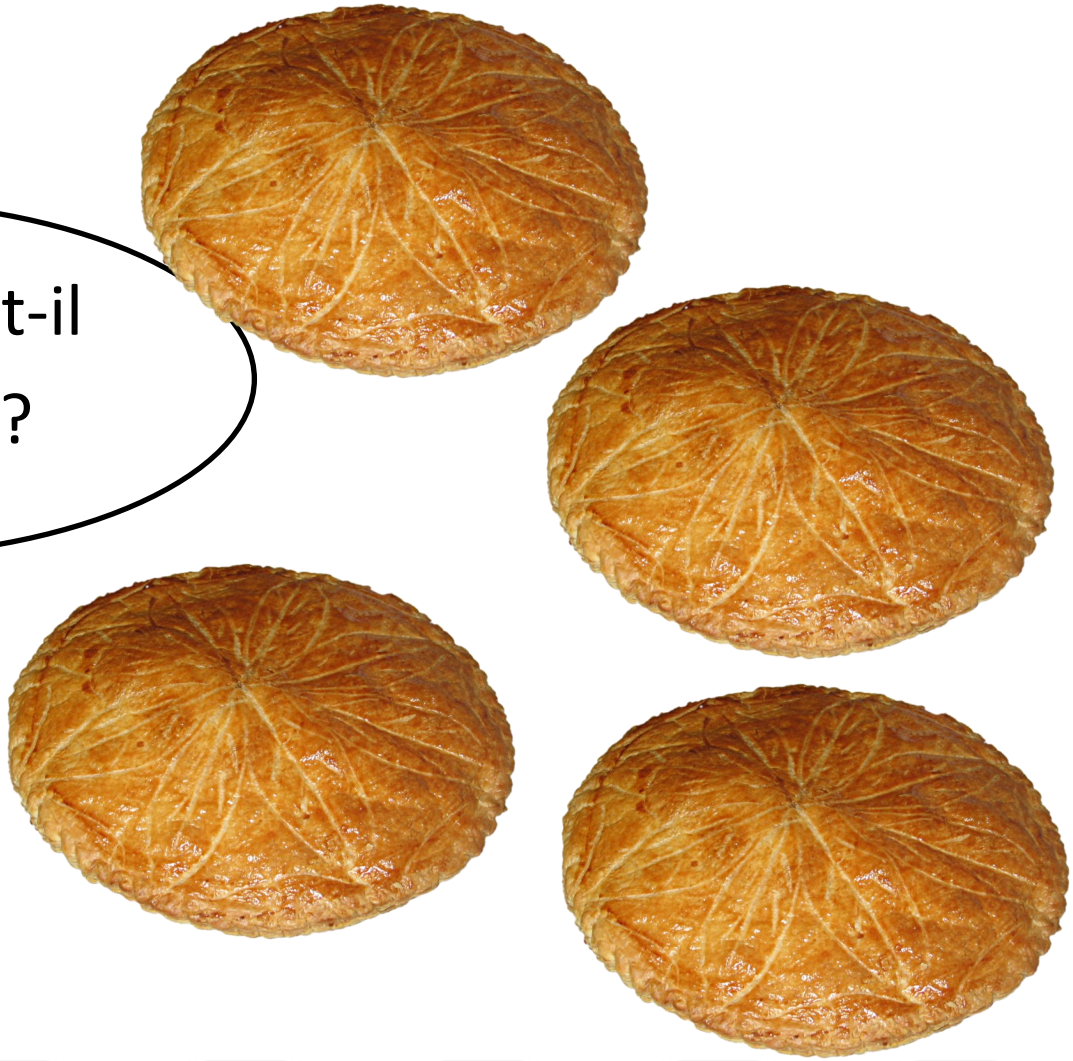

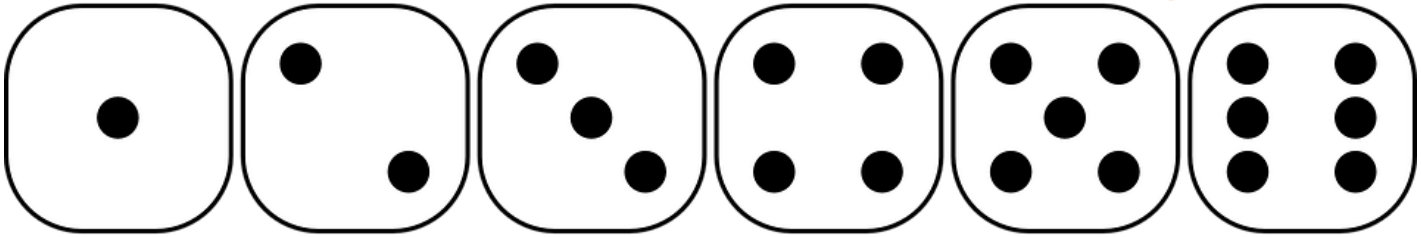

Combien y a-t-il de galettes ?

1 2 3 4 5 6

www.jeuxdecolene.fr

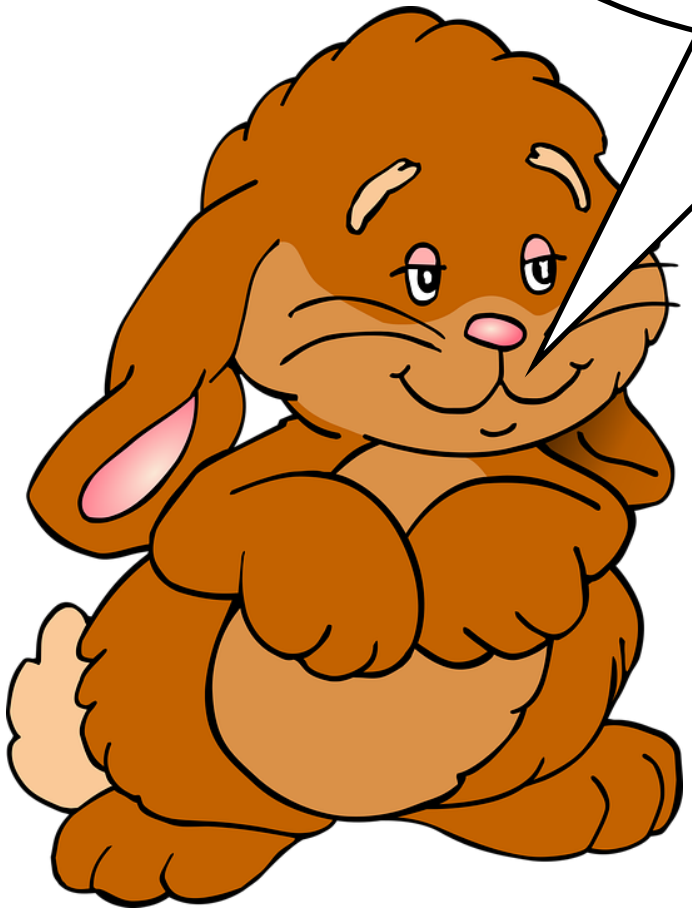

Il y a 4 galettes.

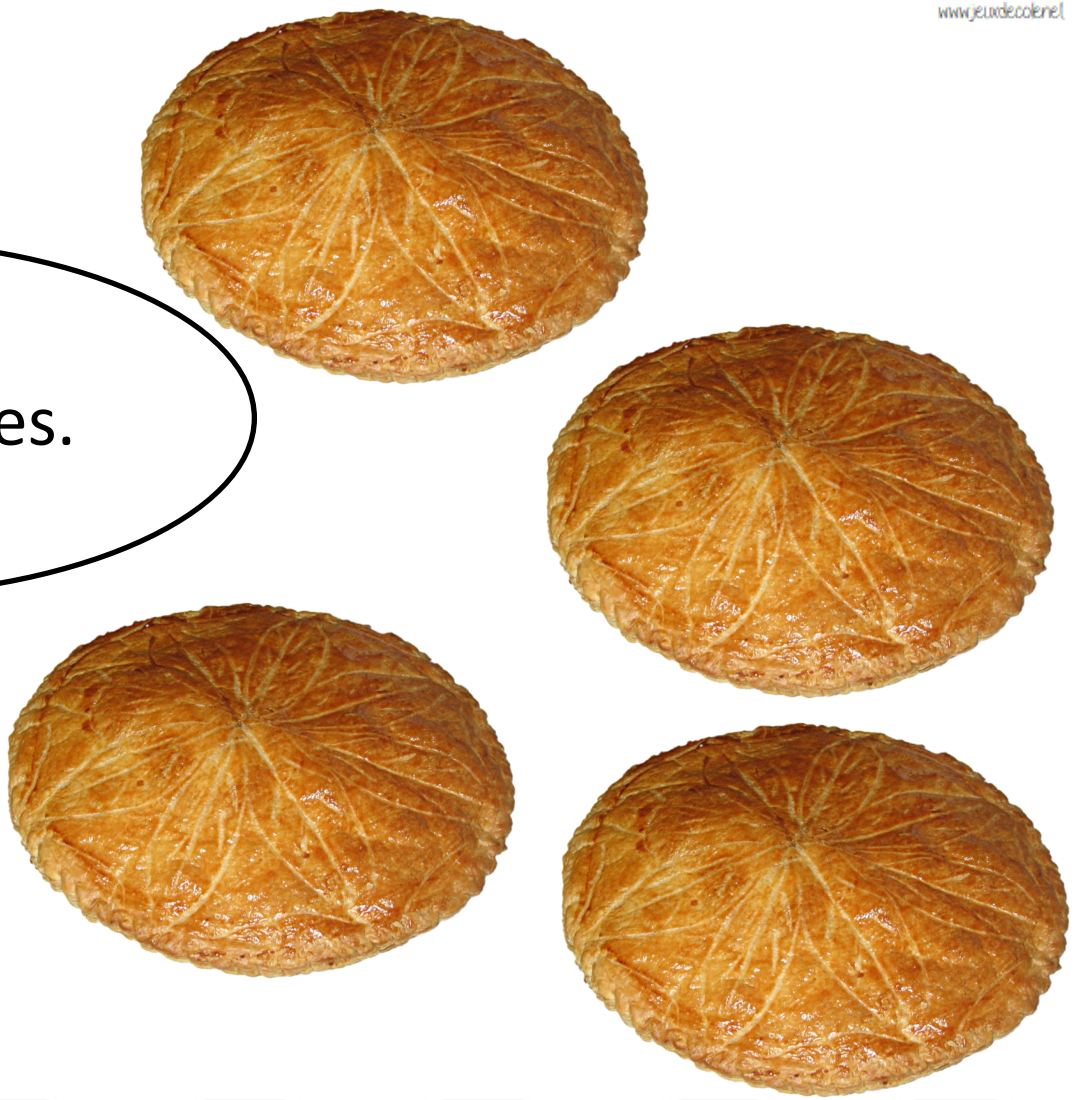

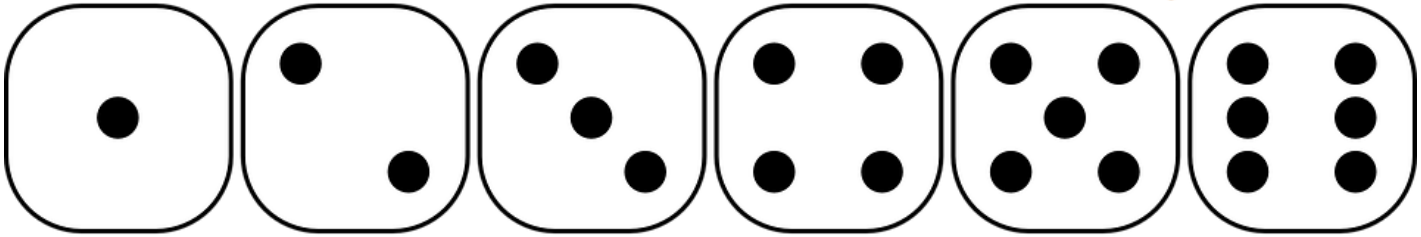

1 2 3 **4** 5 6

www.jeuxdecole.net

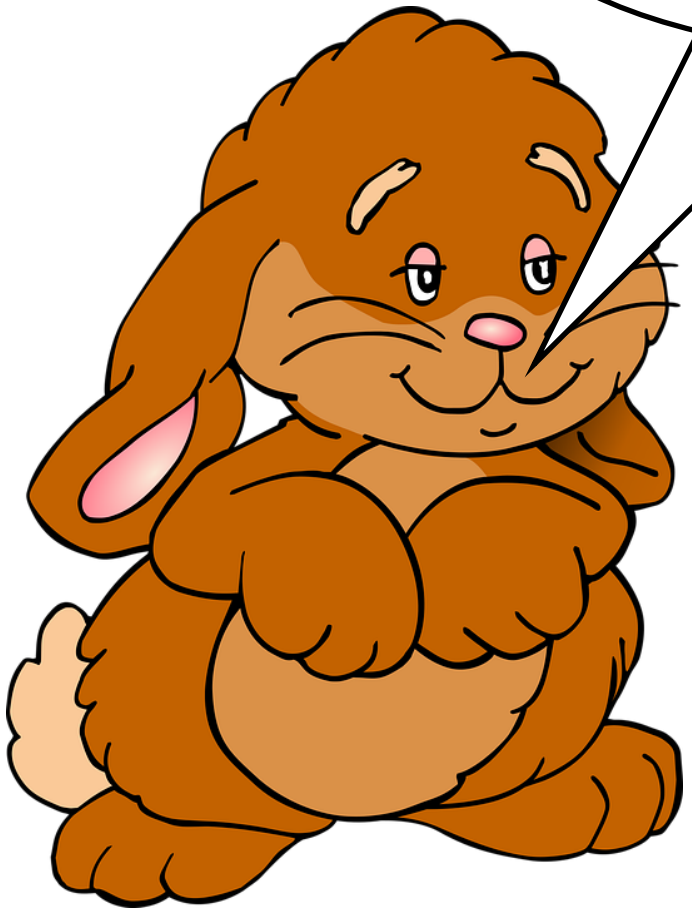

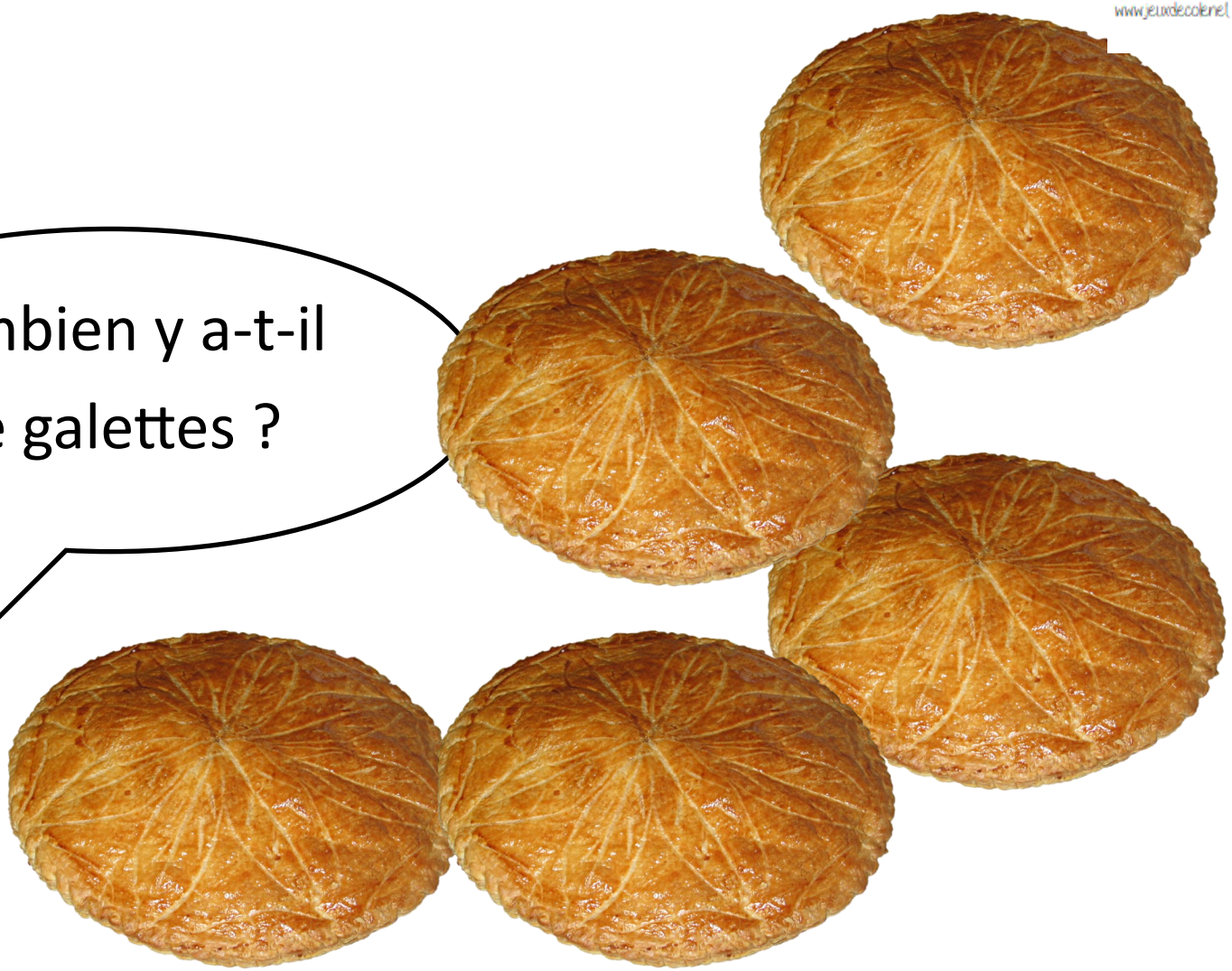

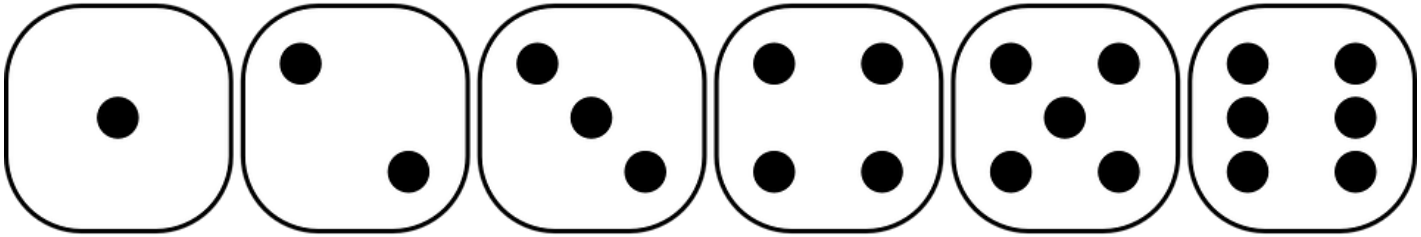

Combien y a-t-il de galettes ?

1 2 3 4 5 6

www.jeuxdecolene.fr

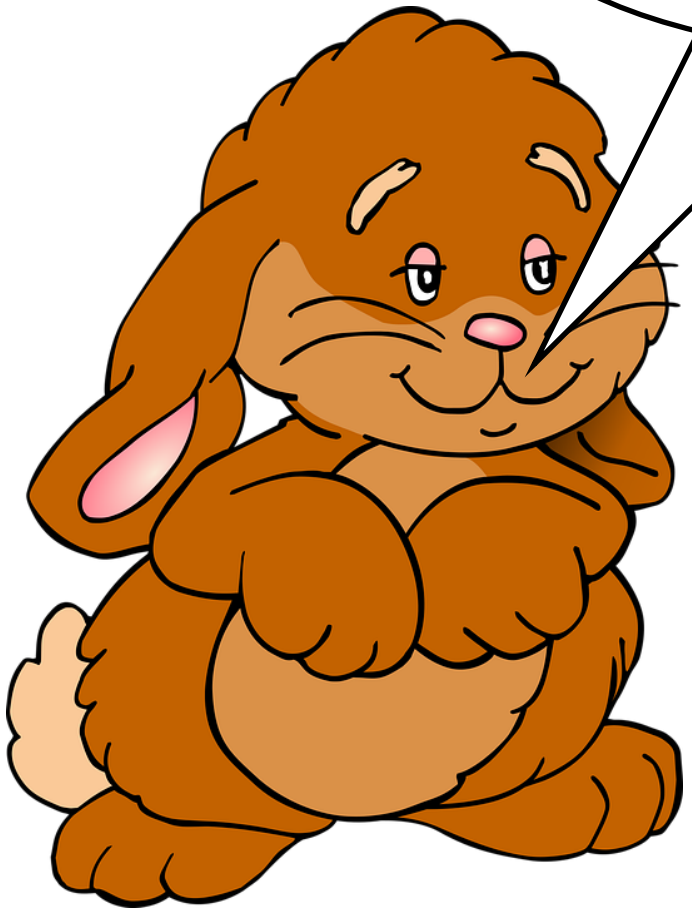

Il y a 5 galettes.

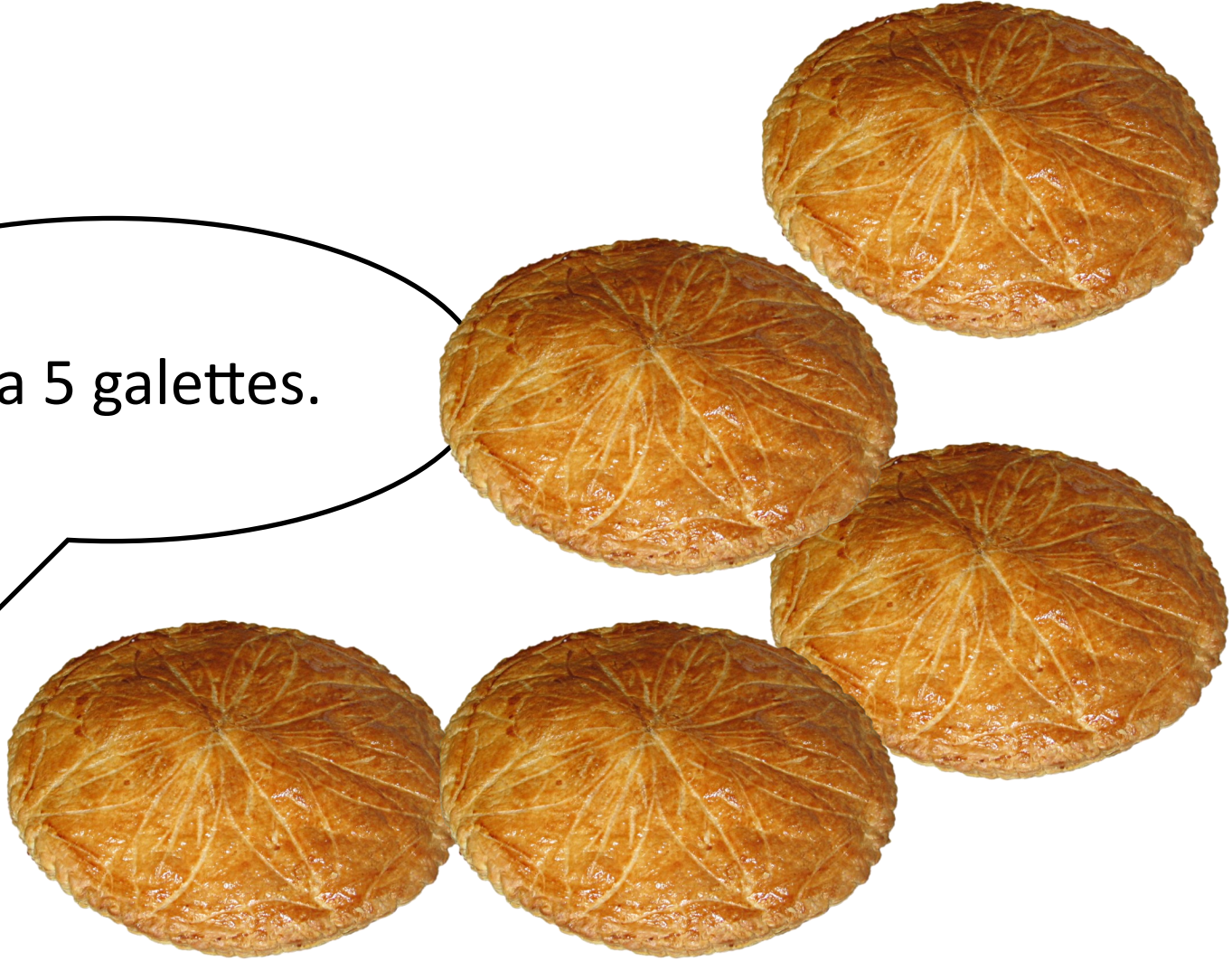

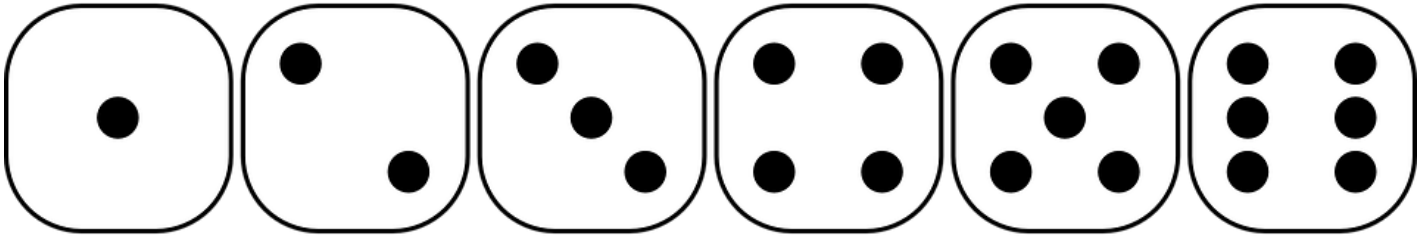

1 2 3 4 **5** 6

www.jeuxdecolenet

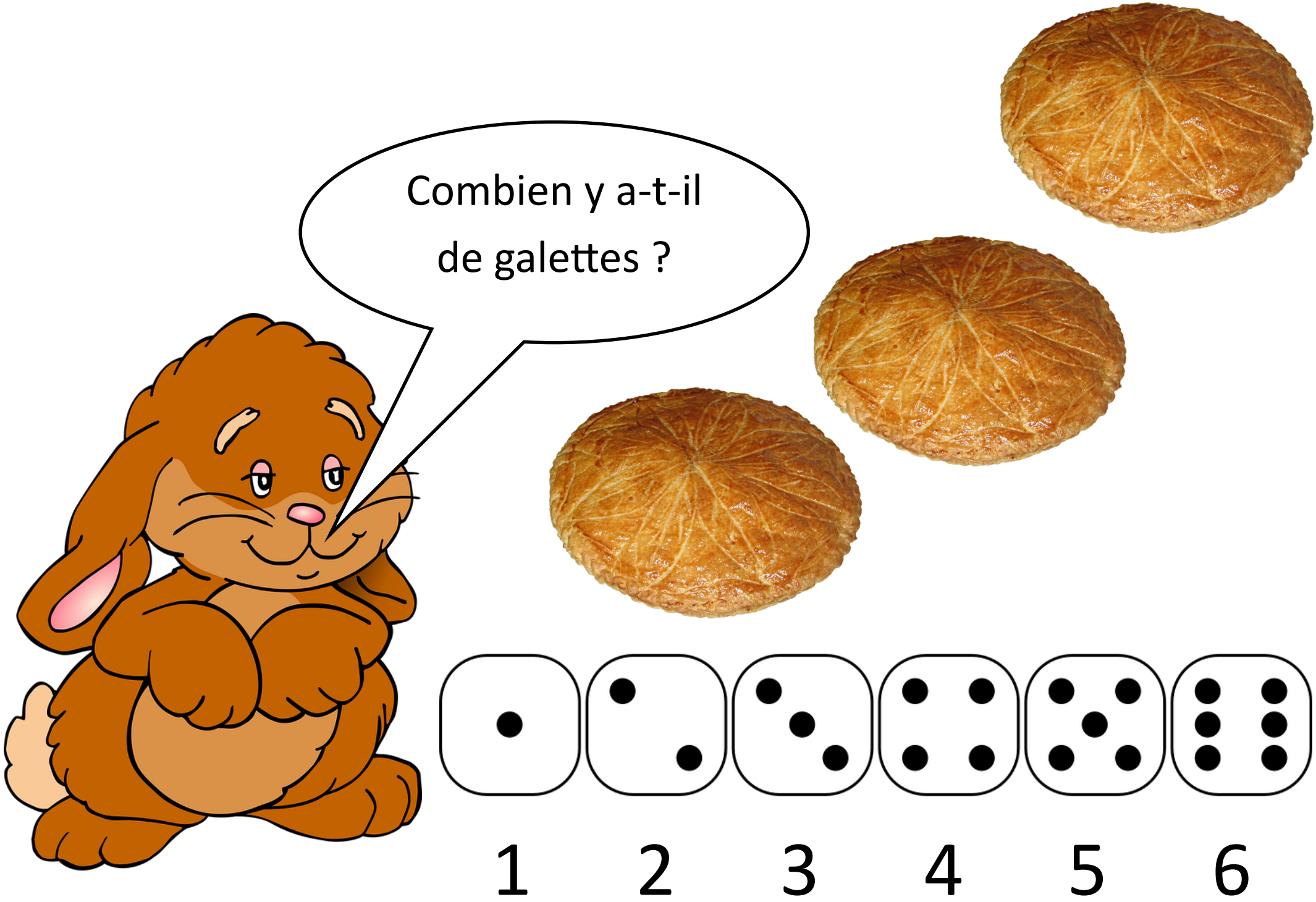

www.jeuxdecolenet

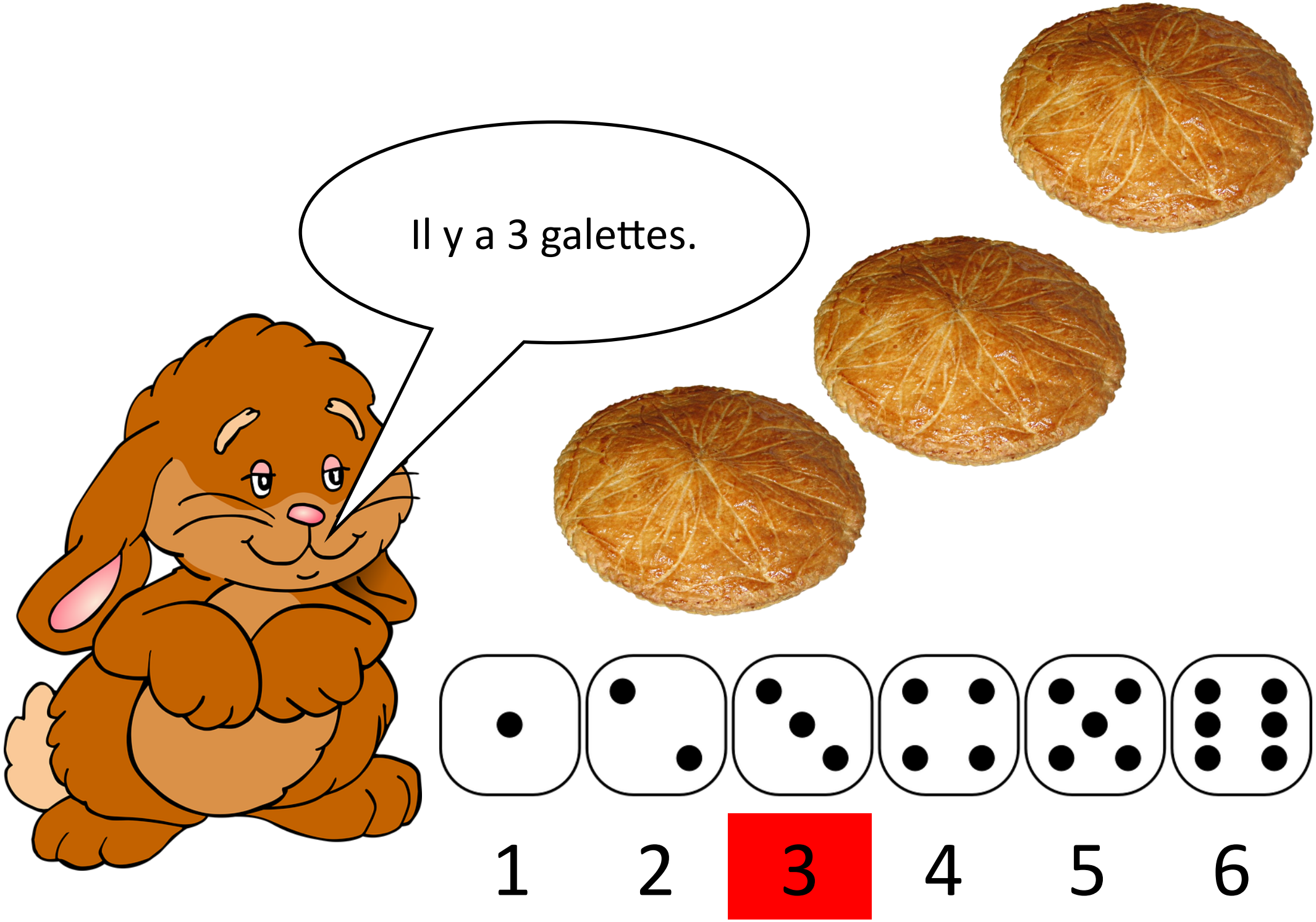

www.jeuxdecolenet

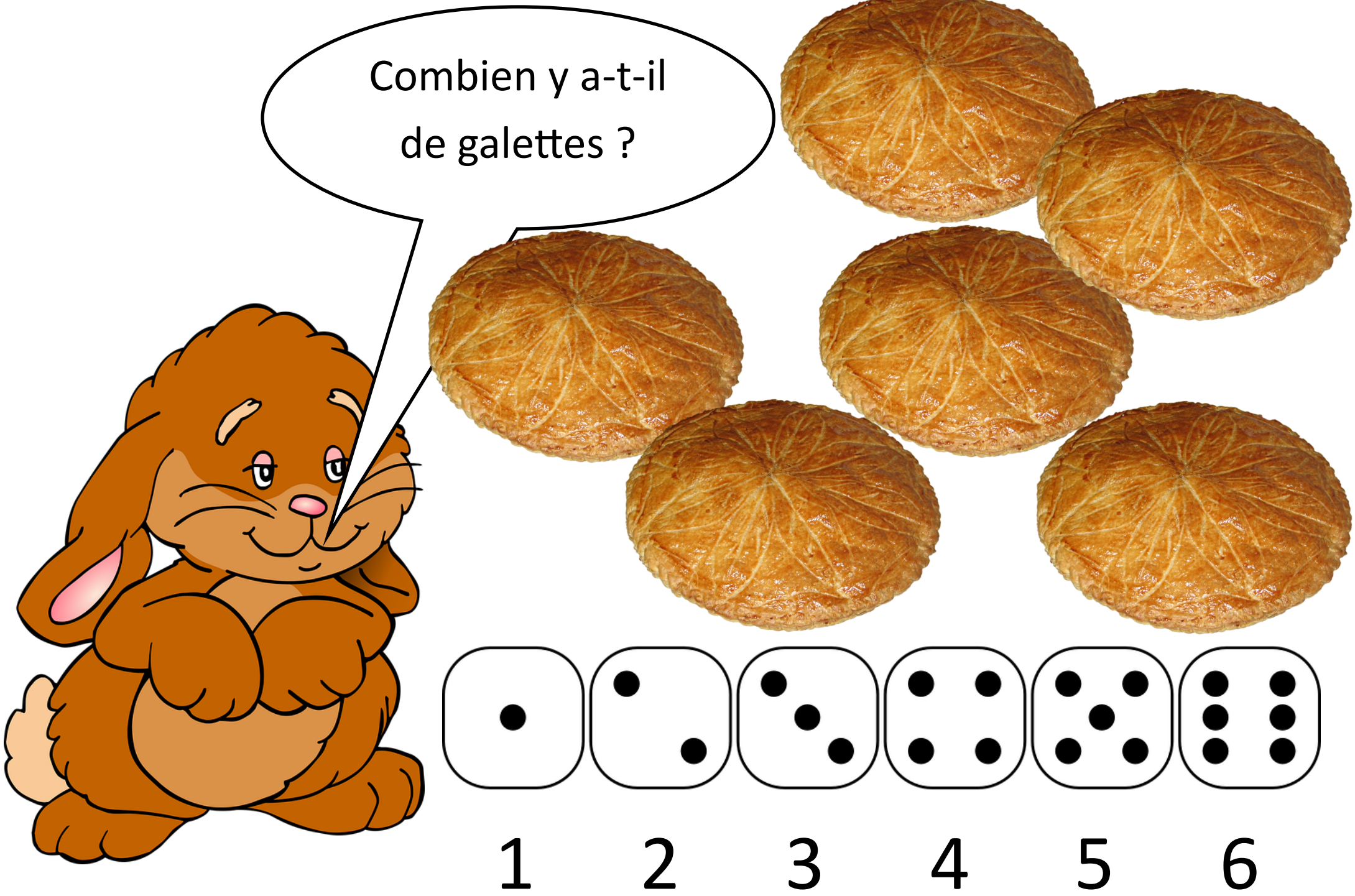

www.jeuxdecolenel

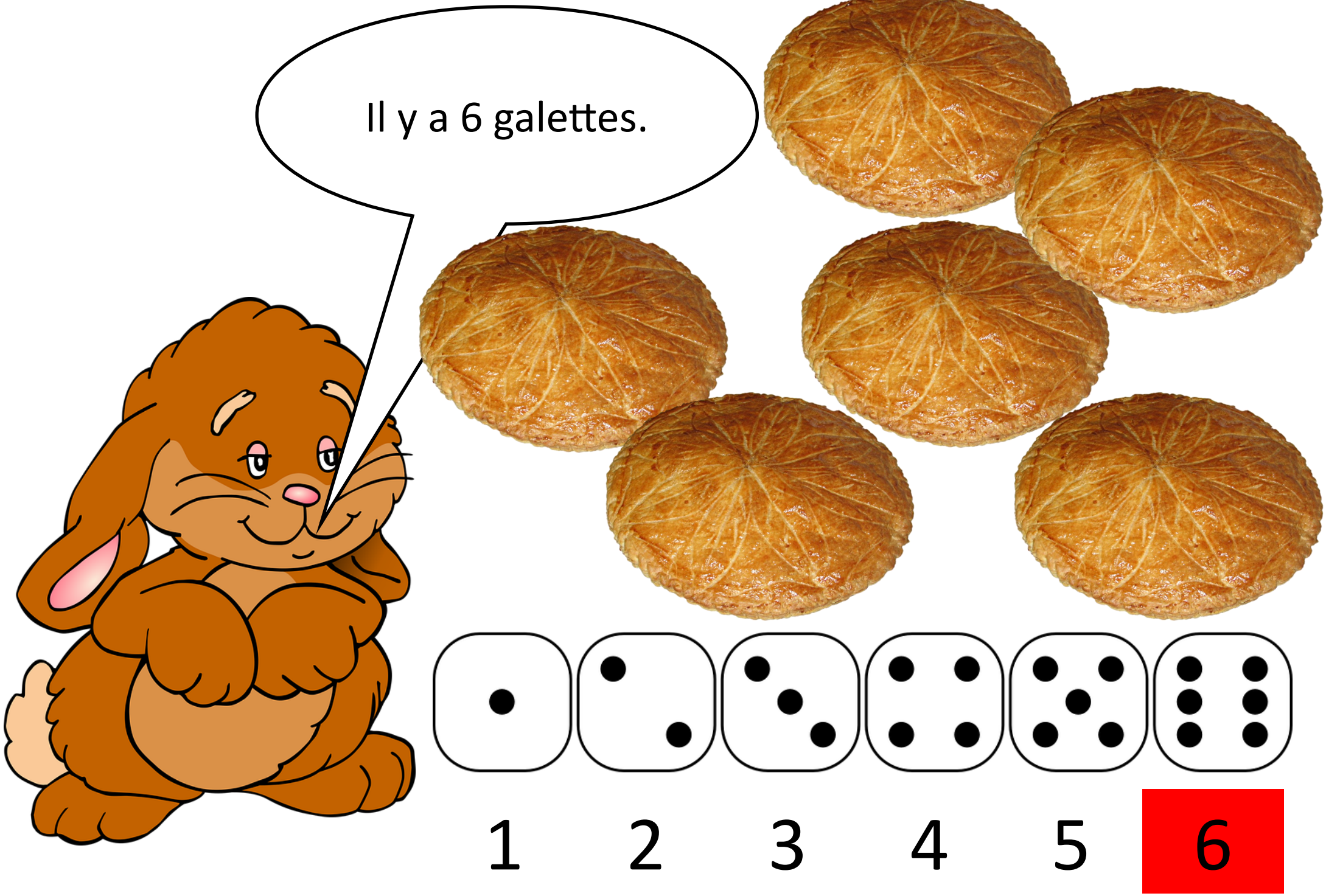